PRINCIPLES & PRACTICE OF

PHYSICS

Chapter 7
Interactions

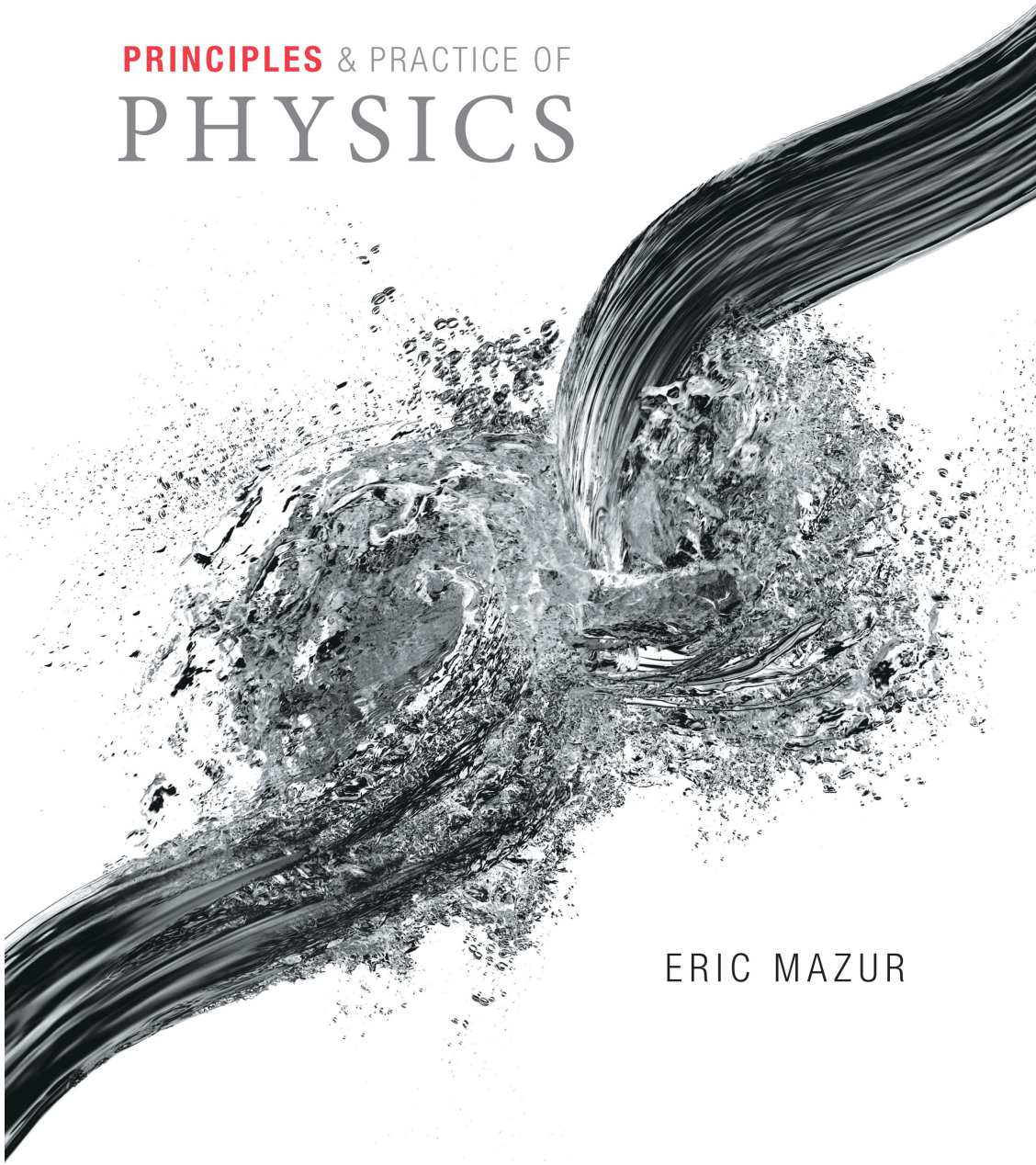

ERIC MAZUR

© 2015 Pearson Education, Inc.

Indeed, there was an exam

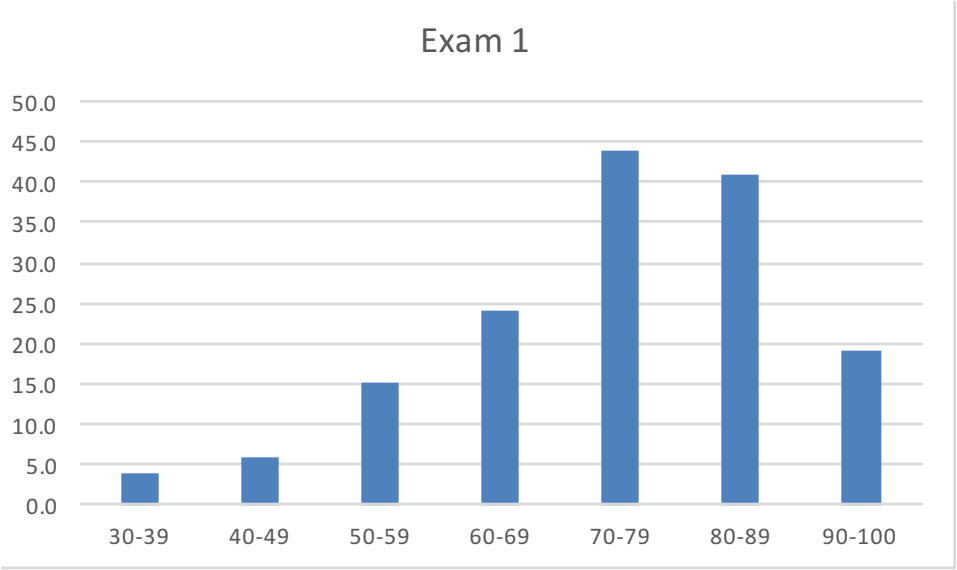

- Average ~76%
- Solution posted
- No homework this week

Q	% correct
1	88.7
2	80.8
3	72.2
4	86.8
5	92.1
6	96
7	52.3
8	85.4
9	82.1
10	86.1
11	95.4
12	96
13	85.4
14	62.3
15	80.1
16	66.2
17	42.4
18	94.7
19	80.8
20	97.4
21	94
22	60.9
23	47.7
24	31.8
25	43.7

© 2015 Pearson Education, Inc.

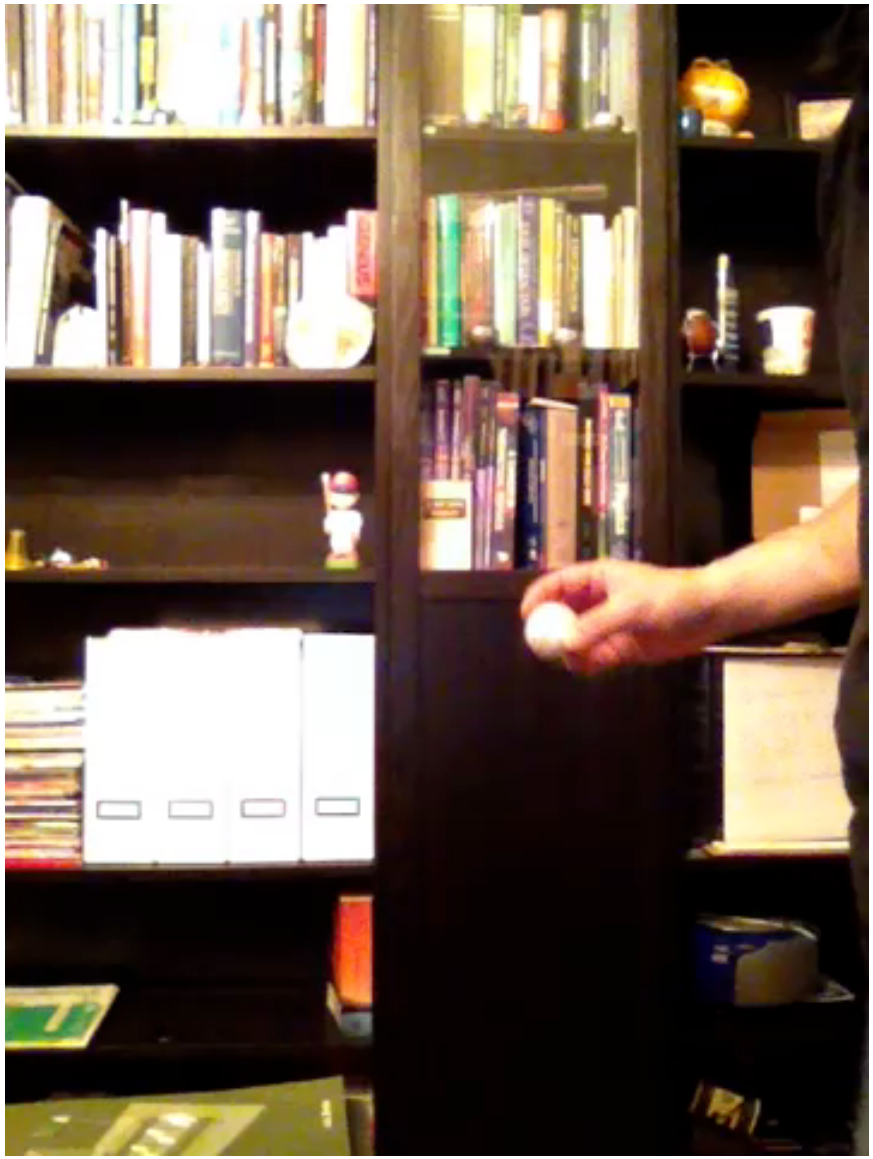

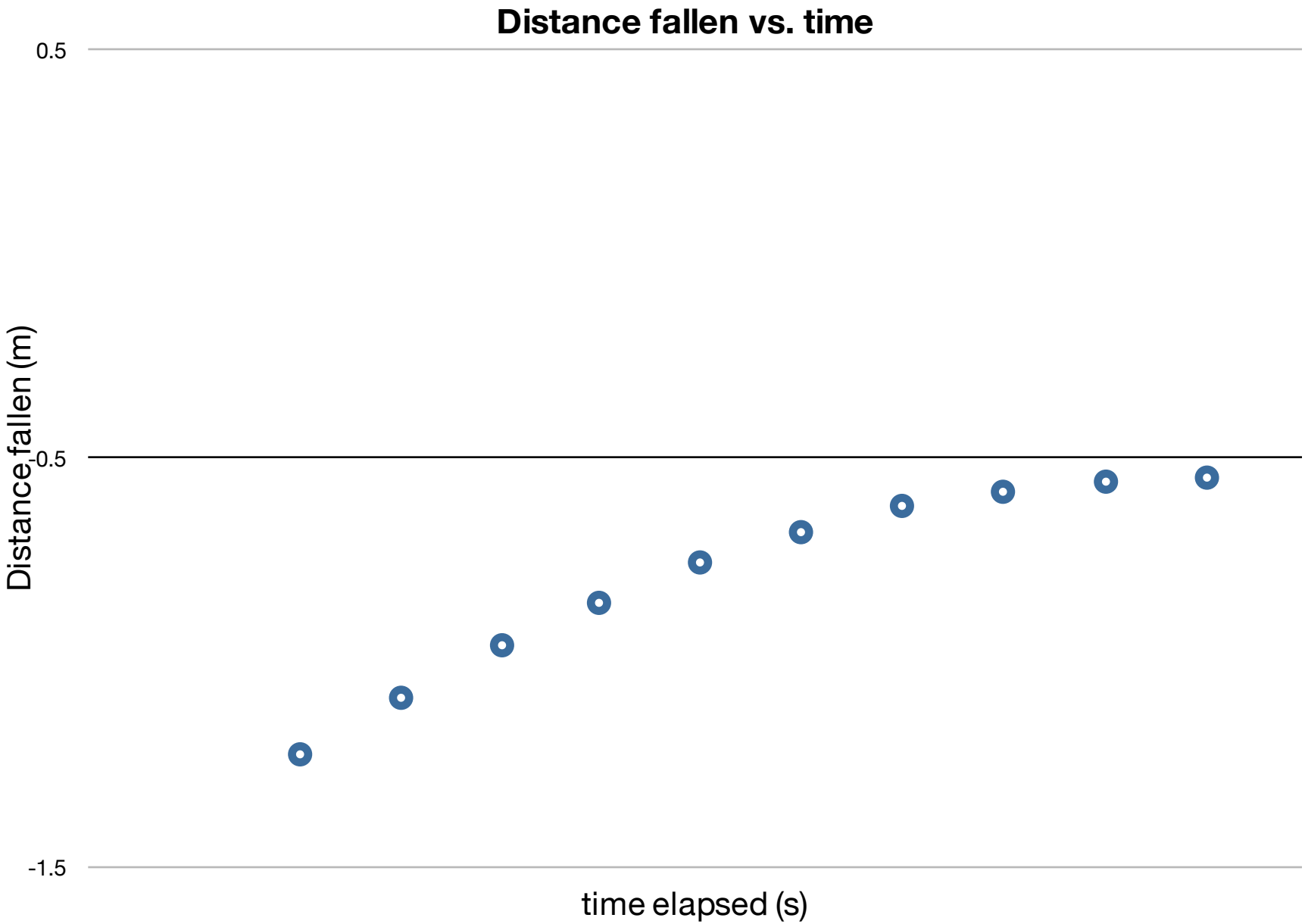
Distance fallen vs. time
0.5
-0.5
-1.5
Distance fallen (m)
time elapsed (s)

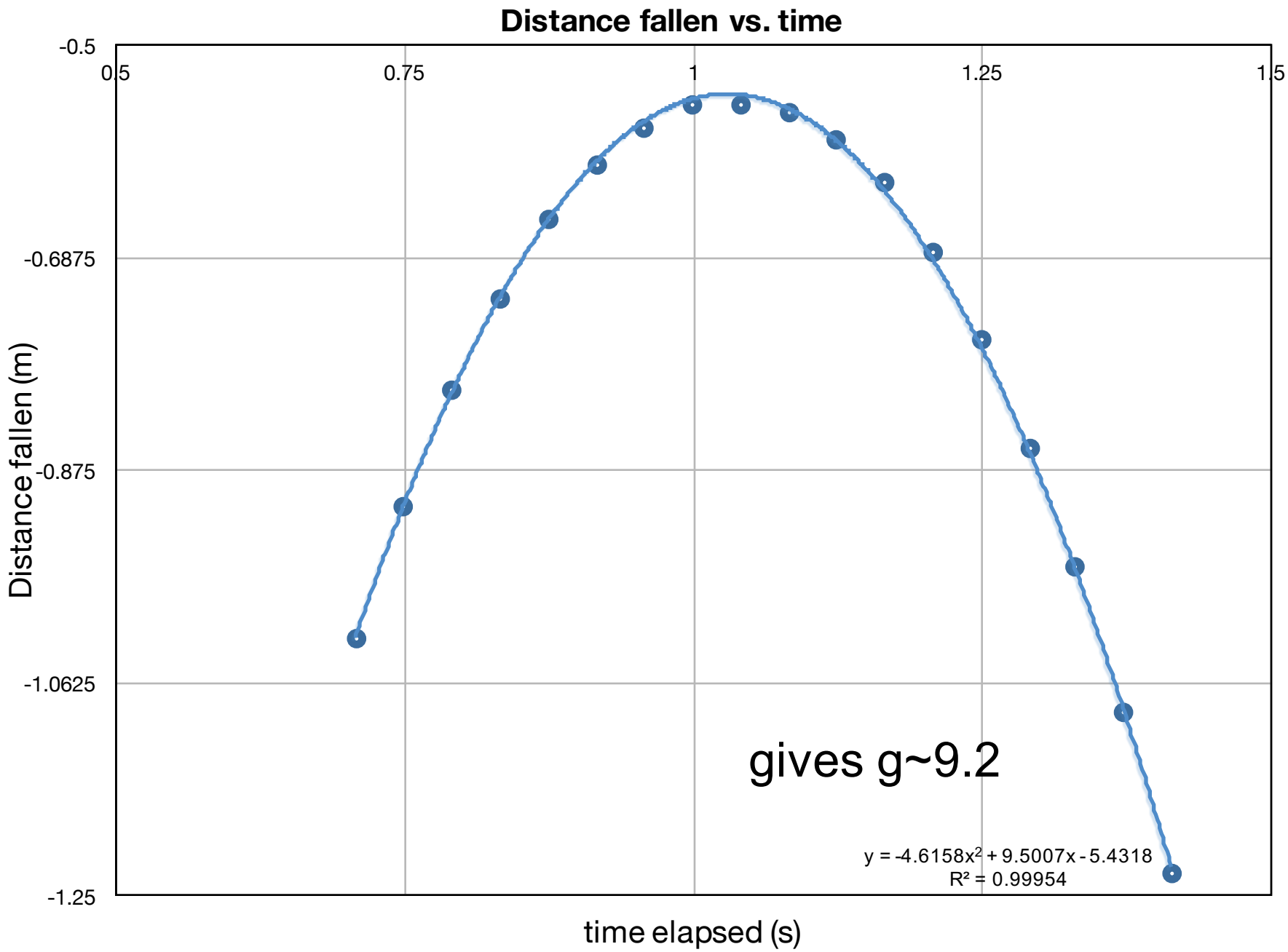
Distance fallen vs. time
-0.5
0.5
0.75
1
1.25
1.5
-0.6875
-0.875
-1.0625
-1.25
Distance fallen (m)
time elapsed (s)
gives g~9.2
y = -4.6158x² + 9.5007x - 5.4318
R² = 0.99954

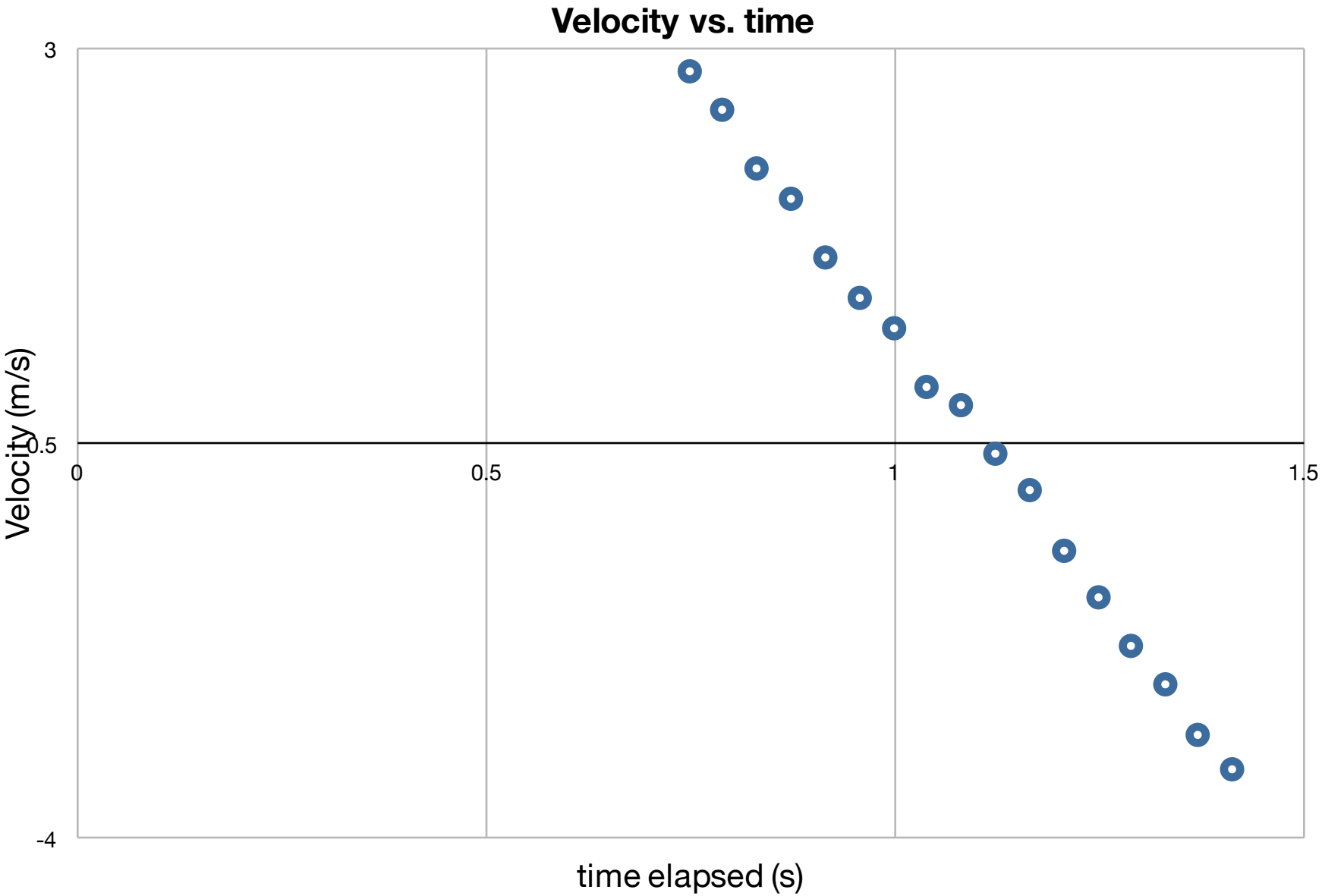

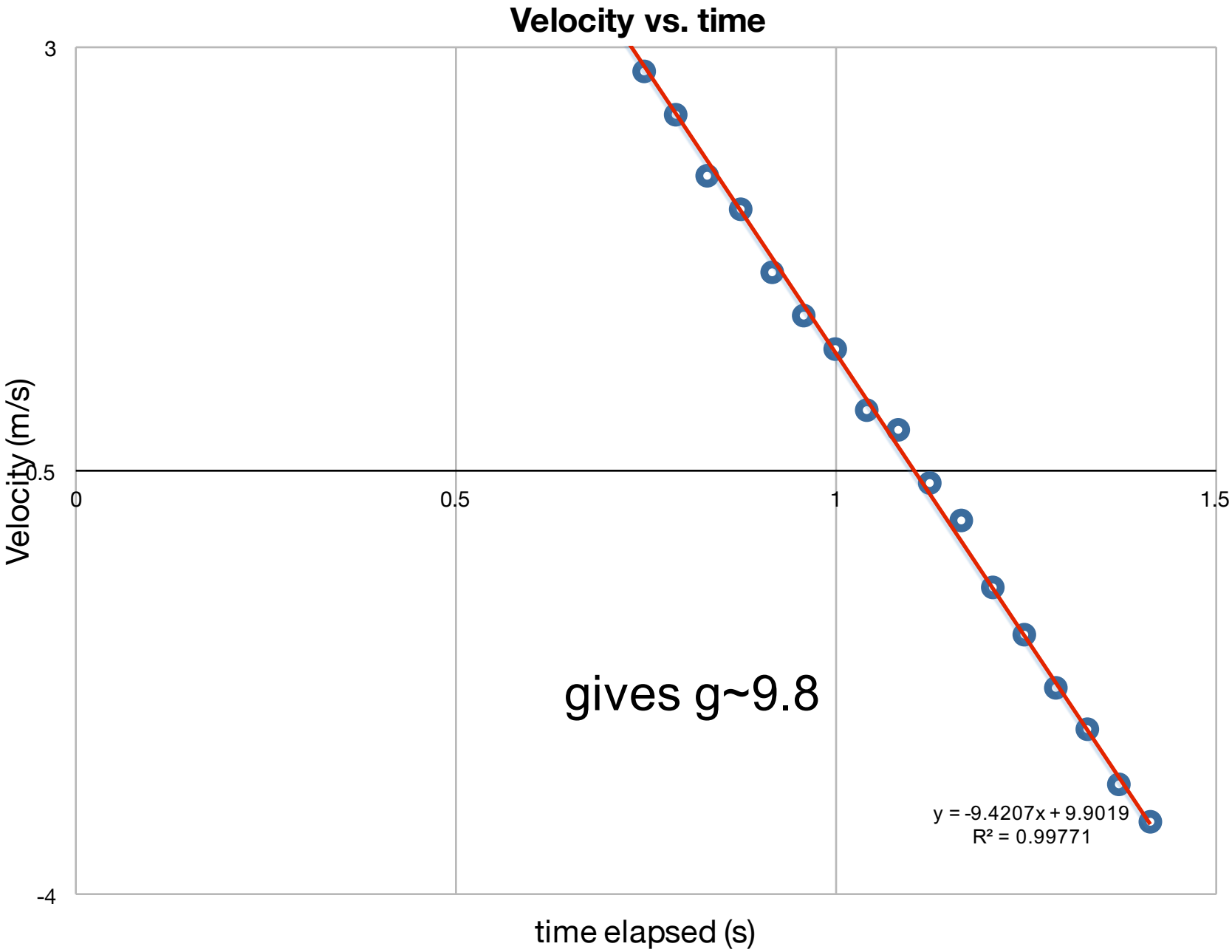

Velocity vs. time
3
-0.5
-4
0
0.5
1
1.5
Velocity (m/s)
time elapsed (s)

Velocity vs. time
3
-0.5
-4
0
0.5
1
1.5
Velocity (m/s)
time elapsed (s)
gives g~9.8
y = -9.4207x + 9.9019
R² = 0.99771

Chapter 7: Interactions

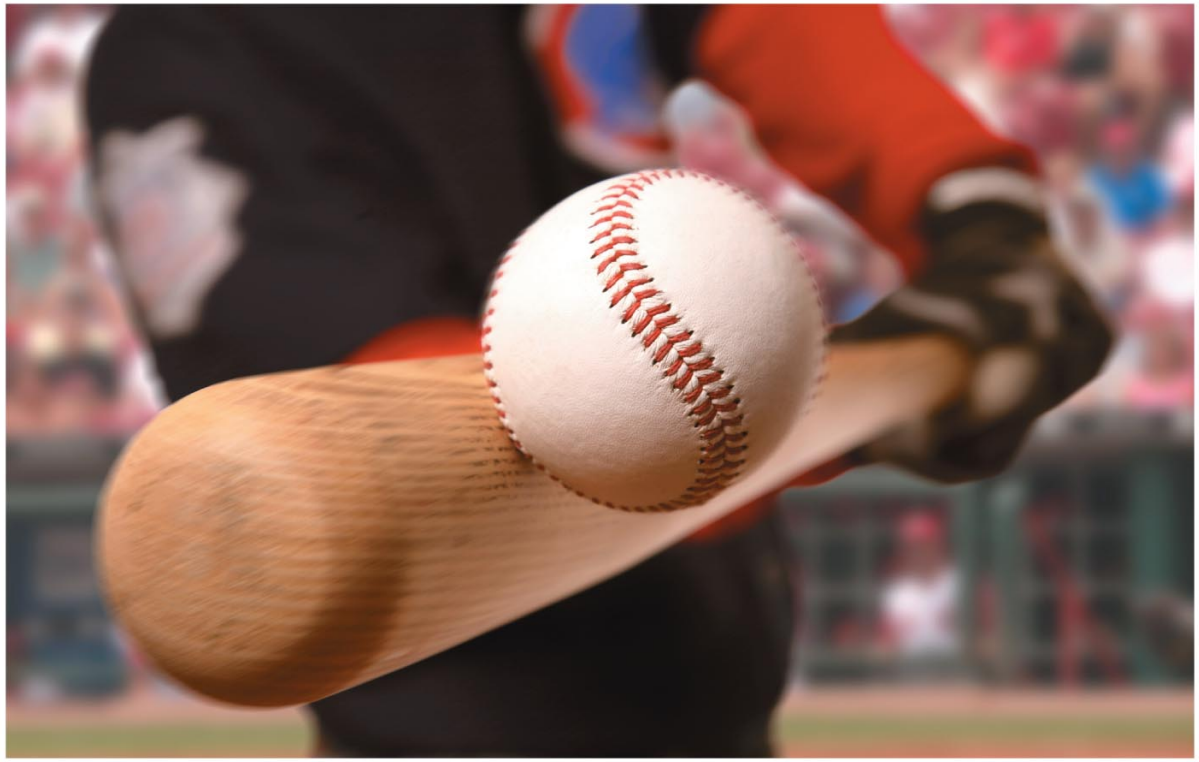

Chapter Goal: To investigate how interactions convert energy from one form to another in physical processes within the universe.

© 2015 Pearson Education, Inc.

Chapter 7 Preview

Looking Ahead: The basics of interactions

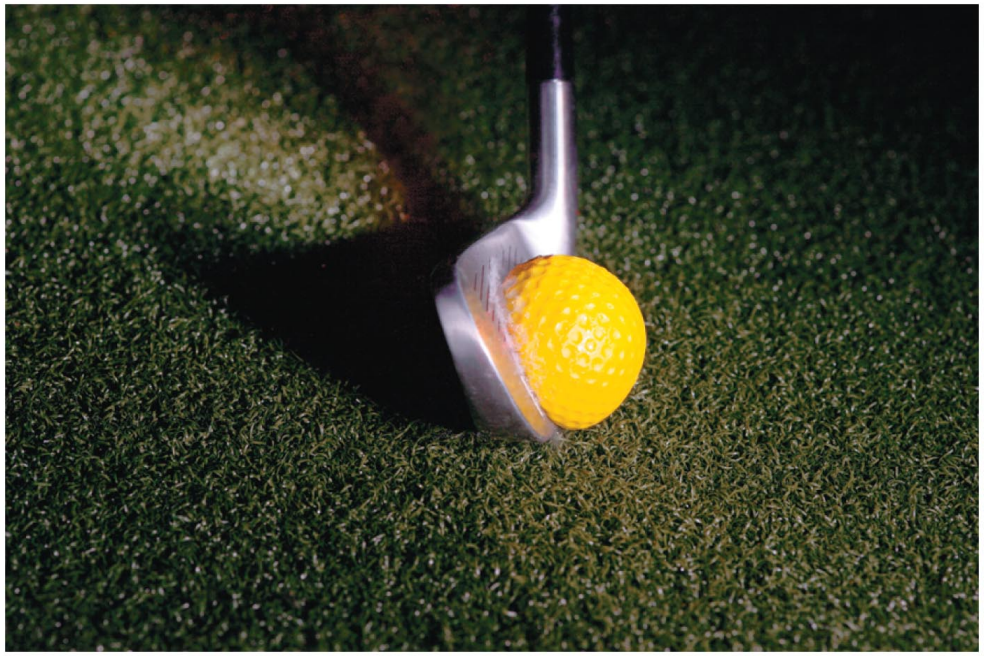

- An **interaction** is an event that produces either a change in physical state or a change in motion.

- You learned that the four fundamental interactions in our universe are gravitational, electromagnetic, weak nuclear, and strong nuclear.

© 2015 Pearson Education, Inc.

Chapter 7 Preview

Looking Ahead: Potential energy

- **Potential energy** is a coherent form of internal energy associated with the **reversible** changes in the configuration of an object or system.
- You will learn about the potential energy associated with **gravitational** and elastic **interactions**.

© 2015 Pearson Education, Inc.

Chapter 7 Preview

Looking Ahead: Energy dissipation during interactions

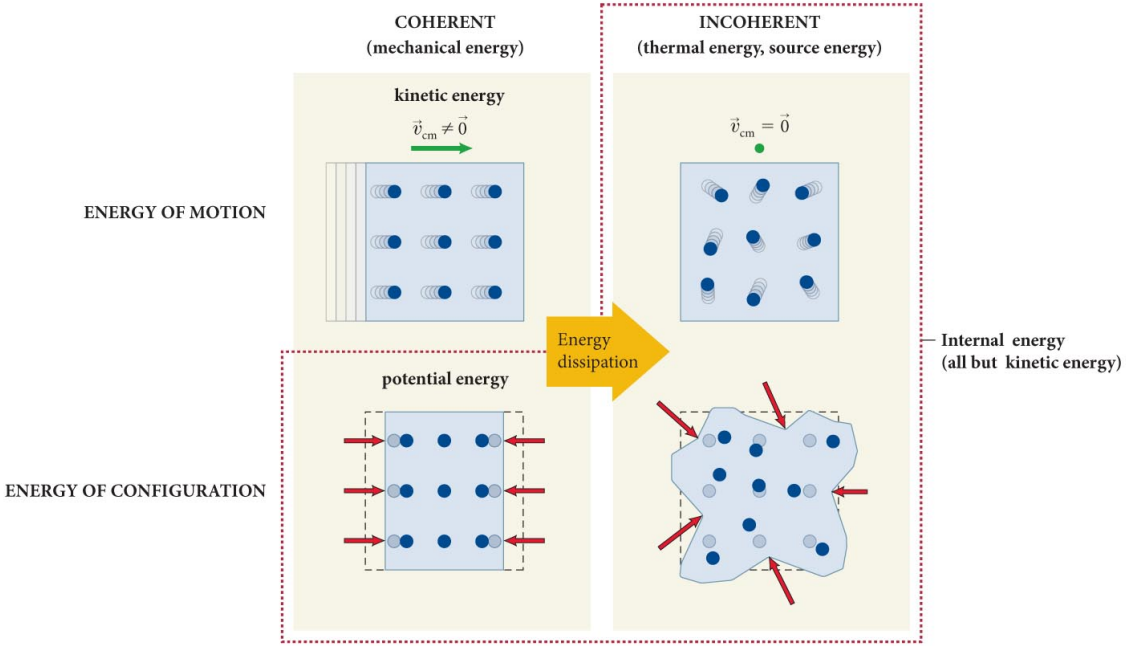

- **Dissipative interactions** are **irreversible** interactions that involve changes in thermal energy.

- You will learn to mathematically account for the types of energy in dissipative and nondissipative interactions.

© 2015 Pearson Education, Inc.

Concepts

© 2015 Pearson Education, Inc.

Section 7.1: The effects of interactions

Section Goals

You will learn to

- Define **interactions** as a mutual influence between two objects that produces either physical change or a change in motion.
- Develop criteria that allow interactions to be identified and classified.

© 2015 Pearson Education, Inc.

Section 7.1: The effects of interactions

- Interactions are mutual influences between two objects that produce change, either change in motion or physical change.

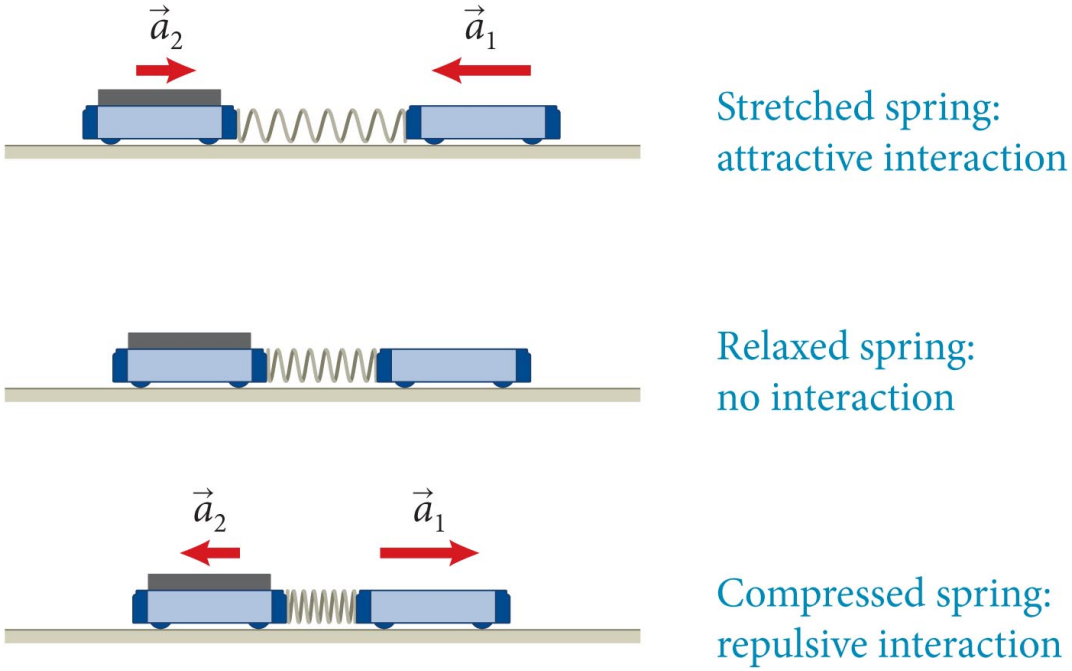

- The figure below shows an interaction between two carts linked by a spring.

© 2015 Pearson Education, Inc.

Checkpoint 7.1

7.1

(a) Imagine holding a ball a certain height above the ground. If you let the ball go, it accelerates downward. An interaction between the ball and what other object causes this acceleration? Is this interaction attractive or repulsive?

(b) Once the ball hits the ground, its direction of travel reverses. Is this reversal the result of an attractive interaction or a repulsive one?

© 2015 Pearson Education, Inc.

Checkpoint 7.1

7.1

(a) Imagine holding a ball a certain height above the ground. If you let the ball go, it accelerates downward. An interaction between the ball and what other object causes this acceleration? Is this interaction attractive or repulsive?

attractive – 2 objects are the ball & earth, accelerated toward each other

(b) Once the ball hits the ground, its direction of travel reverses. Is this reversal the result of an attractive interaction or a repulsive one?

repulsive – same 2 objects, now accelerated apart

© 2015 Pearson Education, Inc.

Section 7.1: The effects of interactions

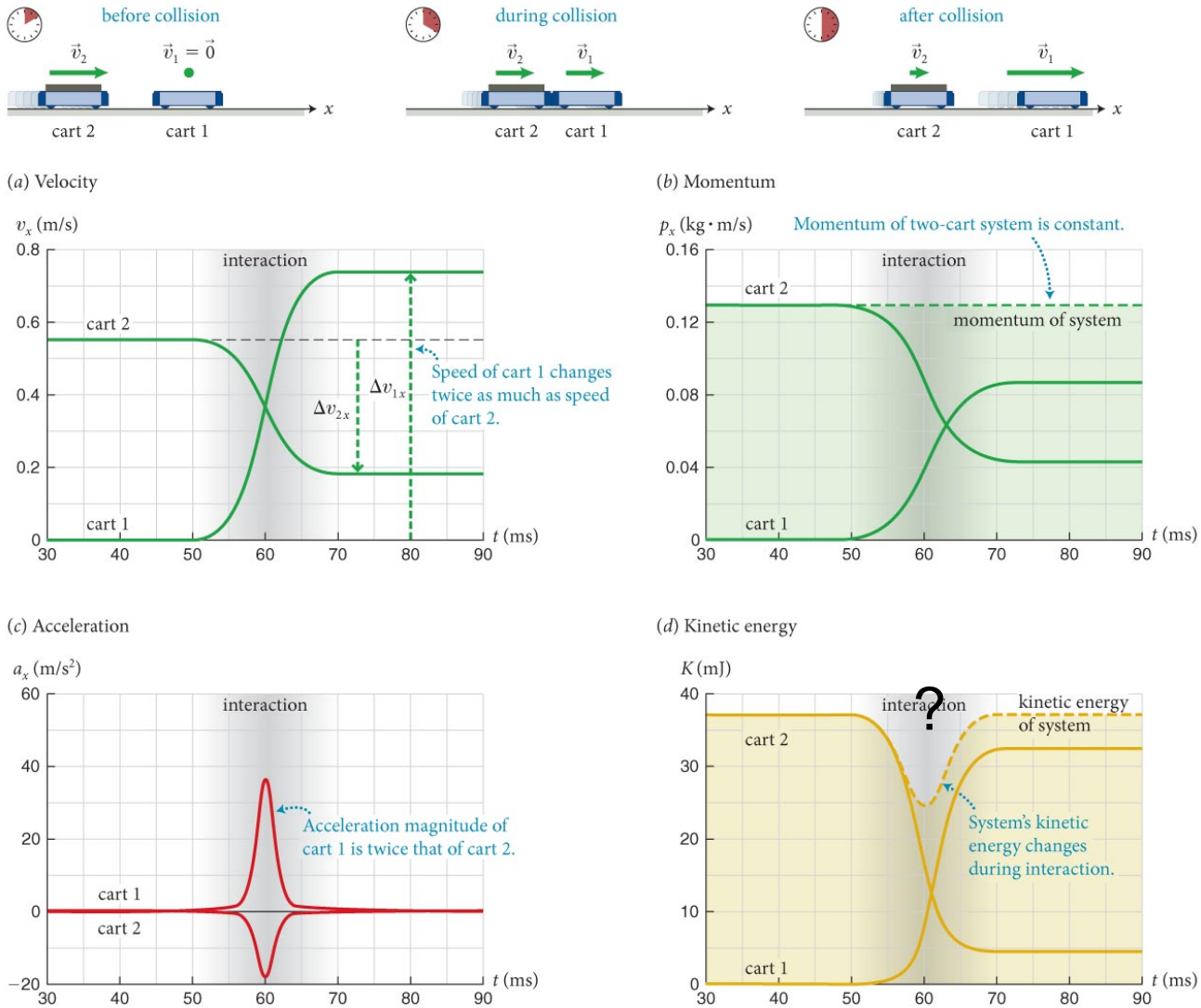

© 2015 Pearson Education, Inc.

Section 7.1: The effects of interactions

- The figure on the previous slide shows data for an **elastic** collision.
- The inertia of cart 1 is m_1 and the inertia of cart 2 is m_2, where $m_2 = 2m_1$.

- We can observe that
  - The relative velocities of the two carts before and after the interaction (or collision) are the same.
  - The momentum of the two-cart system remains constant before, after, and even during the collision.
  - The ratio of the x component of the carts' accelerations is equal to the negative inverse of the ratio of their inertias.
  - Kinetic energy is briefly transferred during the collision

© 2015 Pearson Education, Inc.

Example 7.1 Crash

A small car and a heavy truck moving at equal speeds in opposite directions collide head-on in a totally inelastic collision. Compare the magnitudes of

(a) the changes in momentum and

(b) the average accelerations of the car and the truck.

© 2015 Pearson Education, Inc.

Example 7.1 Crash (cont.)

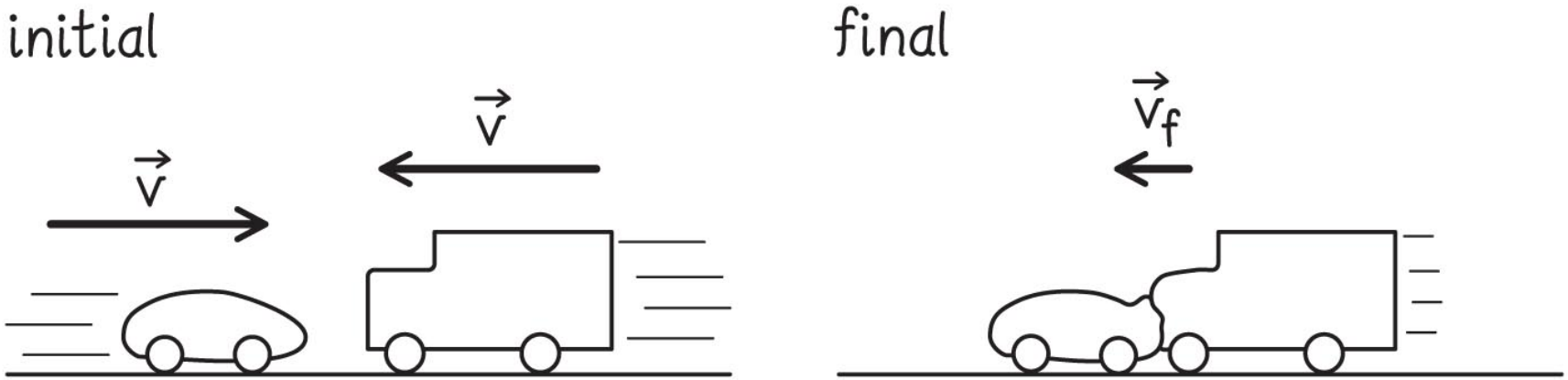

❶ GETTING STARTED I begin by making a sketch of the situation before and after the collision. Before the collision, the truck and car both move at the same speed. After the totally inelastic collision, the two move as one unit with zero relative velocity.

© 2015 Pearson Education, Inc.

Example 7.1 Crash (cont.)

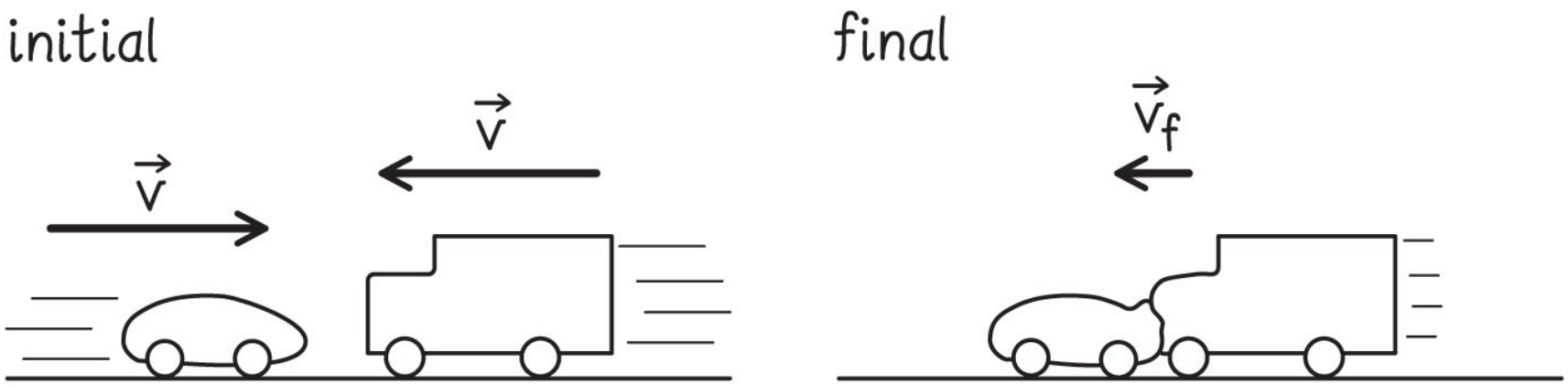

❶ GETTING STARTED Because the inertia m_t of the truck is greater than the inertia m_c of the car, the momentum of the system points in the same direction as the direction of travel of the truck. The combined wreck must therefore move in the same direction after the collision.

© 2015 Pearson Education, Inc.

Example 7.1 Crash (cont.)

❷ DEVISE PLAN

- To compare the changes in momentum, I can apply conservation of momentum to the isolated truck-car system.
- I can obtain the change in velocity by dividing the change in momentum by the inertia.
- Because the changes in velocity occur over the same time interval for both, and because $|a_{avg}| = \Delta v/\Delta t$, the ratio of the accelerations is the same as the ratio of the changes in velocity.

© 2015 Pearson Education, Inc.

Example 7.1 Crash (cont.)

❸ EXECUTE PLAN (*a*) The momentum of the isolated truck-car system does not change in the collision, and so the magnitudes of the changes in momentum for the car and the truck are the same.✔

© 2015 Pearson Education, Inc.

Example 7.1 Crash (cont.)

❸ EXECUTE PLAN (*b*) The change in the x component of the velocity of the truck is $\Delta p_{\mathrm{t}\,x}/m_{\mathrm{t}}$, and the change in the x component of the velocity of the car is $\Delta p_{\mathrm{c}\,x}/m_{\mathrm{c}}$.

Because $m_{\mathrm{t}} > m_{\mathrm{c}}$ and because the magnitudes of the changes in momentum are equal, I conclude that the magnitude of the velocity change of the car is larger than that of the truck.✔

© 2015 Pearson Education, Inc.

Example 7.1 Crash (cont.)

❹ EVALUATE RESULT In any collision the magnitudes of the changes in momentum are the same for the two colliding objects, and so the answer to part *a* does not surprise me.

That the magnitude of the velocity change for the car is larger also makes sense: As my sketch shows, the velocity of the car reverses, whereas the truck slows down somewhat but keeps traveling in the same direction.

© 2015 Pearson Education, Inc.

Section 7.1: The effects of interactions

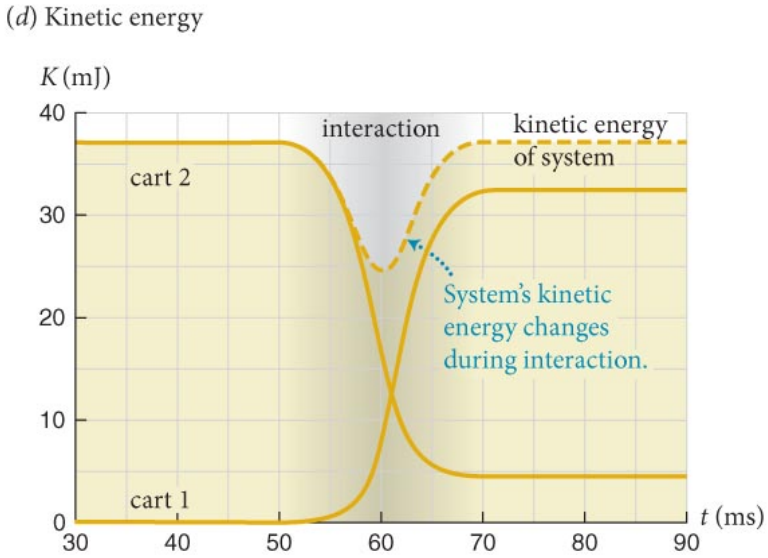

- From Figure 7.2*d* we can conclude that the kinetic energy of the system before the interaction is the same as after the interaction, as required for elastic collisions.
- However, unlike momentum, kinetic energy does not remain constant during the interaction.

© 2015 Pearson Education, Inc.

Section 7.1: The effects of interactions

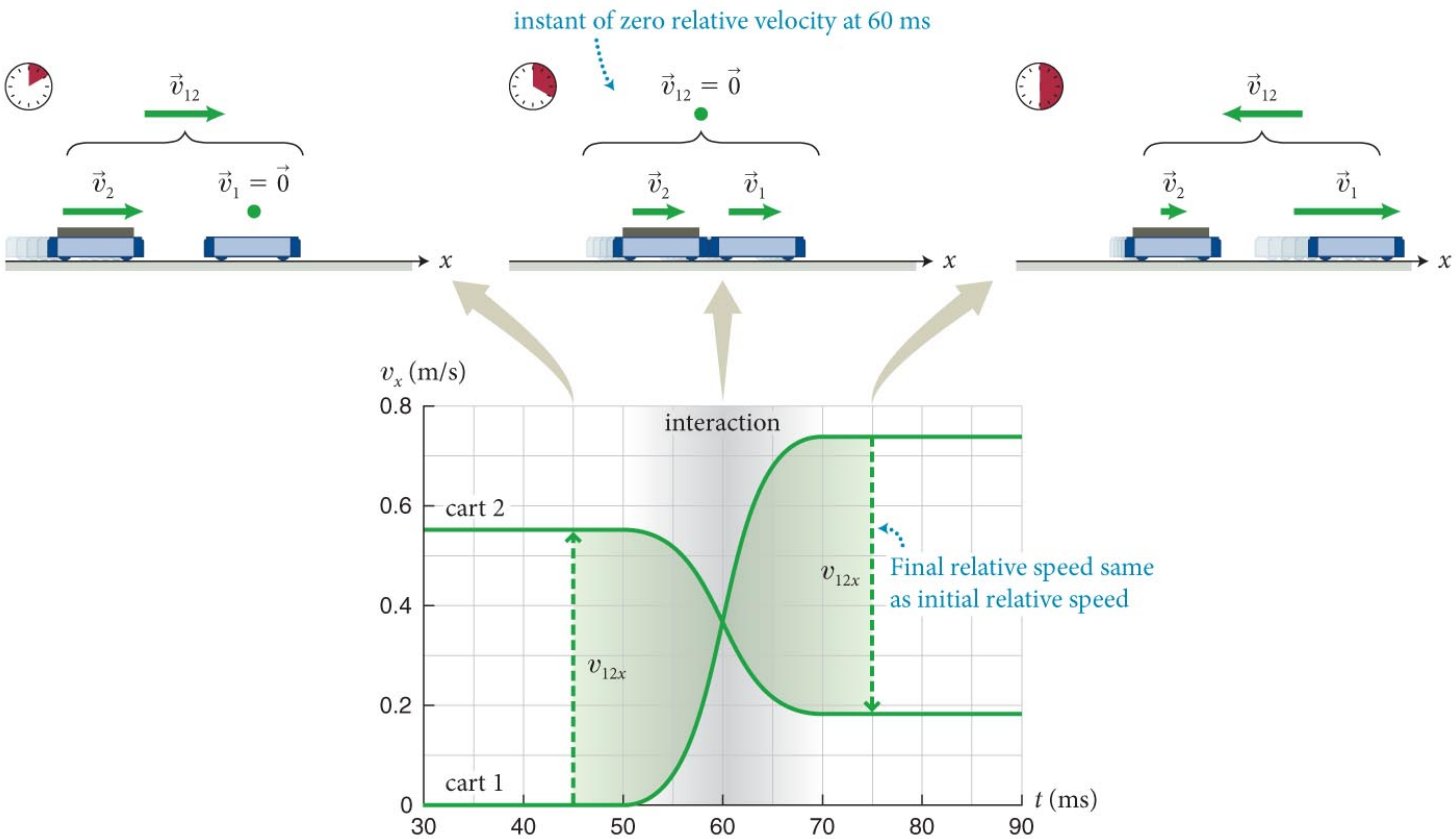

- The figure below shows that whenever two objects interact, their relative speeds have to change, and therefore the kinetic energy of the system must also change *during* the interaction.

© 2015 Pearson Education, Inc.

Section 7.1: The effects of interactions

- So, does the system violate energy conservation during the interaction?
  - No: The kinetic energy "missing" during the interaction has merely been temporarily converted to internal energy. <squish>

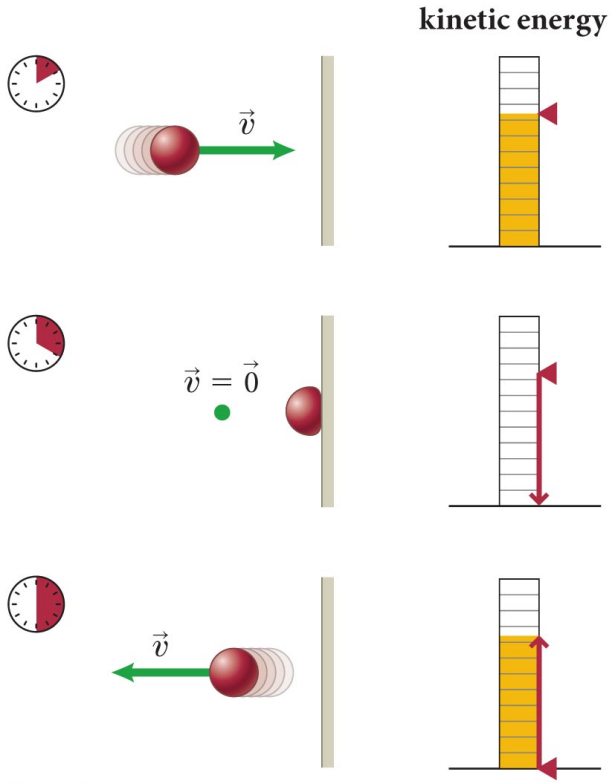

  - As seen in the figure, the kinetic energy of the bouncing ball goes into changing the shape of the ball during the interaction with the wall.
  - As the ball regains its original shape, the kinetic energy that was converted to internal energy reappears as kinetic energy after the collision.

© 2015 Pearson Education, Inc.

Section 7.1: The effects of interactions

- We can summarize the key characteristics of an interaction:
  1. Two objects are needed.
  2. The momentum of an isolated system of interacting objects is the same before, during, and after the interaction.

© 2015 Pearson Education, Inc.

Section 7.1: The effects of interactions

- In addition, for interactions that affect the motion of objects (not all do):
  1. The ratio of the x component of the accelerations of the interacting objects is the negative inverse ratio of their inertias.

$$\frac{a_{1x}}{a_{2x}} = -\frac{m_2}{m_1}$$

or

$$m_1 a_{1x} = -m_2 a_{2x}$$

© 2015 Pearson Education, Inc.

Section 7.1: The effects of interactions

2. The system's kinetic energy changes during the interaction. Part of it is converted to (or from) some internal energy:
   - In elastic collisions, all of the converted energy reappears as kinetic energy after the collisions.
   - In inelastic collisions, *some* of the converted kinetic energy reappears as kinetic energy.

© 2015 Pearson Education, Inc.

Checkpoint 7.4

7.4

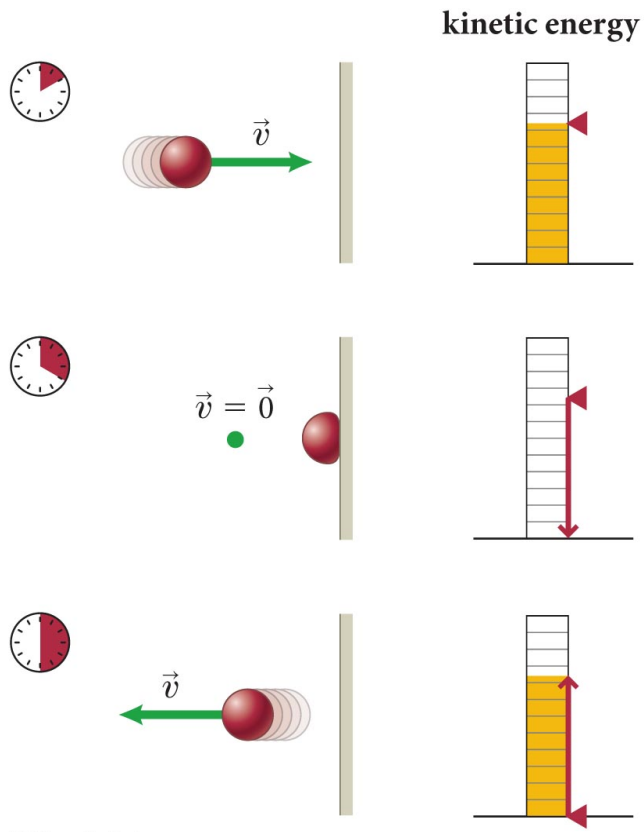

(*a*) In Figure 7.5, what is the momentum of the ball during the collision? (*b*) Is the momentum of the ball constant before, during, and after the collision? If so, why? If not, why not, and for what system is the momentum constant?

© 2015 Pearson Education, Inc.

Checkpoint 7.4

7.4 $p=0$ during the collision – its speed is zero

momentum is constant only when ball is *isolated*

while interacting with the wall, only *net p* is constant

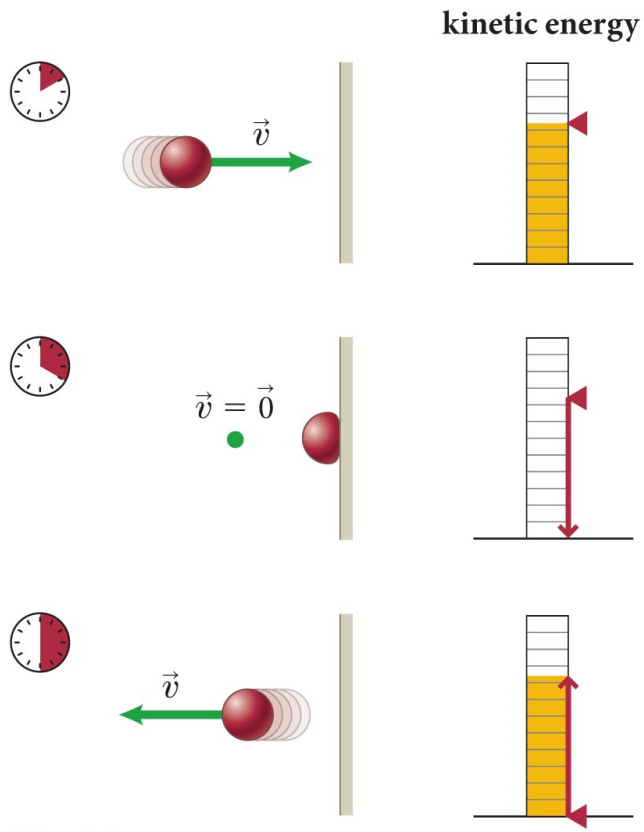

during collision:
system = ball + wall

© 2015 Pearson Education, Inc.

Section 7.1
Question 1

A pool ball collides head-on and elastically with a second pool ball initially at rest. Which properties of the system made up of the two balls change during the interaction. Answer all that apply.

1. Momentum
2. Kinetic energy
3. The sum of all forms of energy in the system

© 2015 Pearson Education, Inc.

Section 7.1
Question 1

A pool ball collides head-on and elastically with a second pool ball initially at rest. Which properties of the system made up of the two balls change during the interaction. Answer all that apply.

1. Momentum
2. ✔ Kinetic energy – v_{12} is briefly zero
3. The sum of all forms of energy in the system

© 2015 Pearson Education, Inc.

Section 7.2: Potential energy

Section Goals

You will learn to

- Identify **potential energy** as the part of the converted kinetic energy in a collision or interaction that is temporarily stored in reversible changes of physical state.
- Recognize that potential energy is a type of **internal energy**.
- Describe the fundamental interactions responsible for **gravitational potential energy** and **elastic potential energy**.

© 2015 Pearson Education, Inc.

Section 7.2: Potential energy

- In any interaction, the part of the converted kinetic energy that is temporarily stored as internal energy and is then converted back to kinetic energy after the transaction is called **potential energy (*U*)**.
- Potential energy is stored in reversible changes in the *configuration state* of the system or the spatial arrangement of the system's interacting components.
- There are many forms of potential energy related to the way the interacting objects arrange themselves spatially.

© 2015 Pearson Education, Inc.

Section 7.2: Potential energy

- When you squeeze a ball or a spring, you change the configuration state of the atoms that make up the ball or spring.
- Reversible deformation corresponds to changes in **elastic potential energy**.

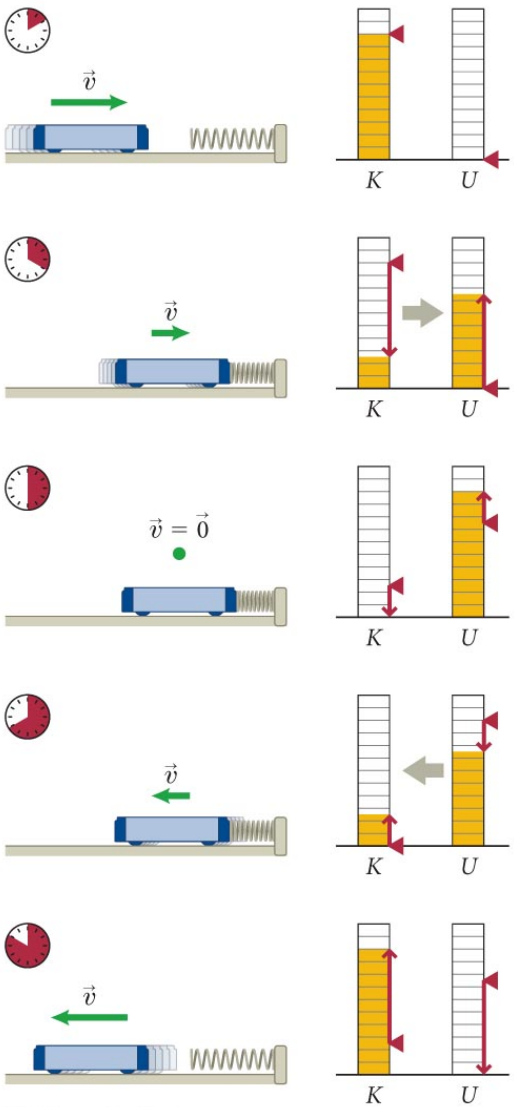

- As seen in the figure, during the interaction between cart and spring, the kinetic energy is temporarily converted to elastic potential energy in the spring.

© 2015 Pearson Education, Inc.

Section 7.2: Potential energy

- Are all deformations elastic and reversible?
- No – try to bend your pencil. Too far?
- Paper clip – can break it by repeated bending. (Also note that it heats up!)
- Can make *nearly* ideal springs, etc., but real materials are complicated

© 2015 Pearson Education, Inc.

Section 7.2: Potential energy

- If you throw a ball up in the air, you change the configuration state of the ball-Earth system.
- As the ball moves upward, the form of potential energy called **gravitational potential energy** is stored in the system in exchange for kinetic energy
- As the ball moves back toward the Earth, gravitational potential energy converts back to kinetic energy and the ball speeds up.
- **Potential energy is the form of internal energy associated with reversible changes in the configuration state of an object or system. Potential energy can be converted entirely to kinetic energy.**

© 2015 Pearson Education, Inc.

Exercise 7.2 Launch

A ball is pressed down on a spring and then released from rest. The spring launches the ball upward. Identify the energy conversions that occur between the instant the ball is released and the instant it reaches the highest point of its trajectory.

© 2015 Pearson Education, Inc.

Exercise 7.2 Launch (cont.)

SOLUTION As the spring expands, elastic potential energy stored in the spring is converted to kinetic energy of the ball.

As the ball travels upward, it slows down and the kinetic energy is converted to gravitational potential energy of the ball-Earth system.✔

© 2015 Pearson Education, Inc.

Checkpoint 7.5

7.5

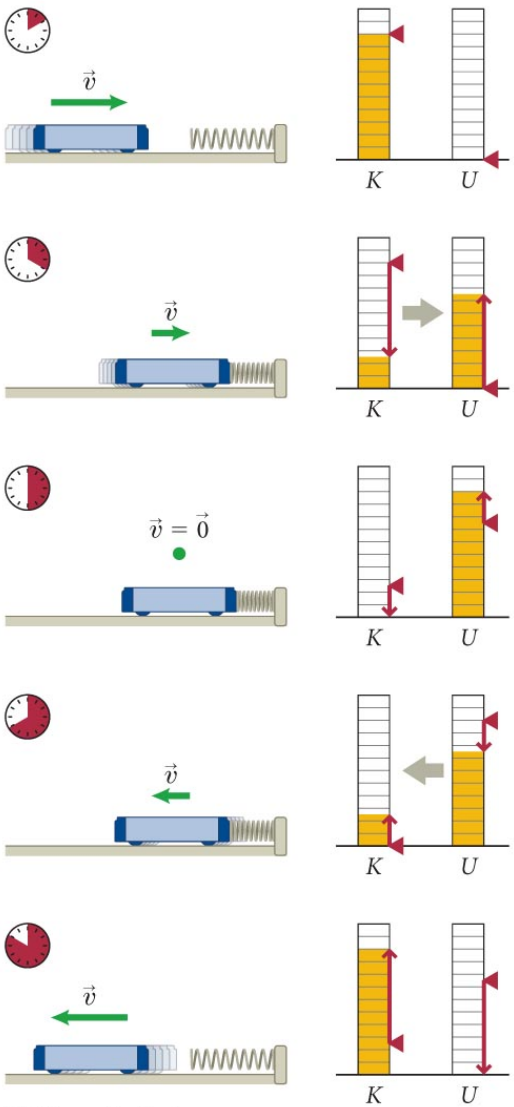

In Figure 7.7, the initial speed of the cart is v_i. Assuming no potential energy is initially stored in the spring, how much potential energy is stored in the spring at the instant depicted in the middle drawing?

How about at the instant depicted in the bottom drawing?

(Give your answers in terms of m, v_i, and v.)

© 2015 Pearson Education, Inc.

Checkpoint 7.5

7.5

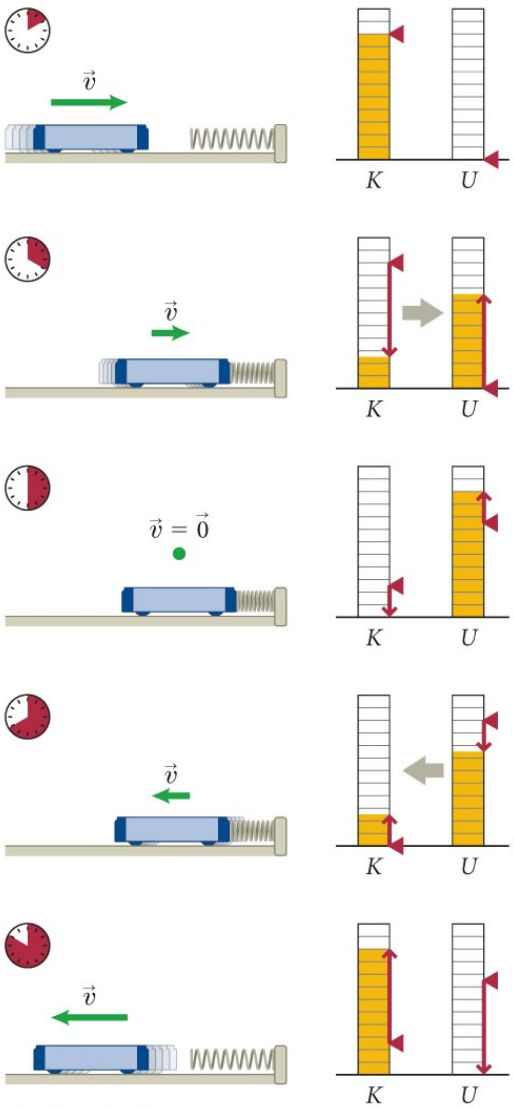

Top: all kinetic energy, $K_i = \frac{1}{2}mv^2$

Middle: cart stops, all potential energy

conservation implies $U_m = K_i = \frac{1}{2}mv^2$

Bottom: all kinetic again

conservation: $K_f = U_m = K_i = \frac{1}{2}mv^2$

© 2015 Pearson Education, Inc.

Section 7.3: Energy dissipation

Section Goals

You will learn to

- Identify dissipated energy as the part of the converted kinetic energy in a collision or interaction that does not reappear after the process.
- Classify energy into the categories of motion energy/configuration energy and coherent energy/incoherent energy.
- Understand how **internal energy** is quantified in this classification scheme.

© 2015 Pearson Education, Inc.

Section 7.3: Energy dissipation

- Part of the converted kinetic energy that does not reappear after an **inelastic** collision is said to be *dissipated*.
- To illustrate the idea of energy dissipation, consider the example shown below:
  - Coherent deformation (reversible): A piece of paper that is gently bent returns spontaneously to its original shape.
  - Incoherent deformation (irreversible): If crumpled, it does not regain its original shape.

(*a*) Coherent deformation: reversible

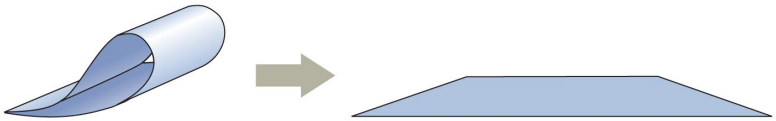

(*b*) Incoherent deformation: irreversible

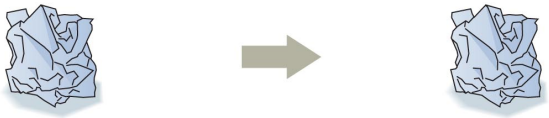

© 2015 Pearson Education, Inc.

Section 7.3: Energy dissipation

- In coherent deformations there is a pattern to the displacement of atoms.
- By deforming an object in this manner, you store potential energy in it. When you release the object, this potential energy converts back to kinetic energy.
- In incoherent deformations, the atoms are randomly displaced.
- When you release the object, the atoms get in one another's way and the object cannot regain its original shape.

© 2015 Pearson Education, Inc.

Section 7.3: Energy dissipation

- We can now give a complete classification of energy:
  - The sum of a system's kinetic energy and potential energy is called the system's **mechanical energy** or **coherent energy**.
  - A system can also have **incoherent energy** associated with the incoherent motion and configuration of its parts.
  - An important part of a system's incoherent energy is its **thermal energy**.

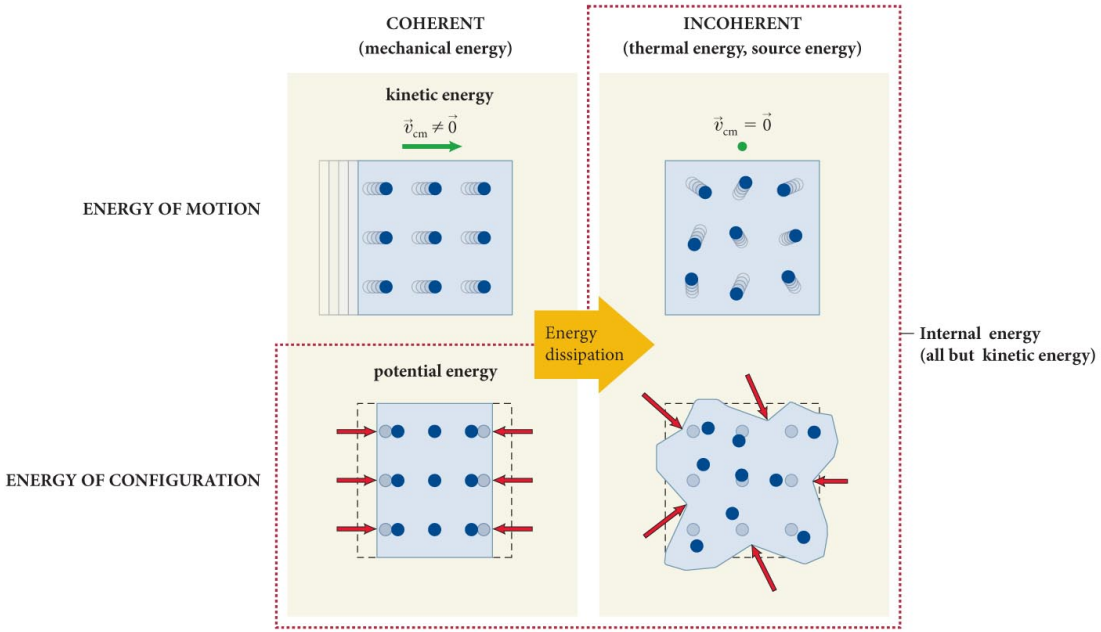

  - The higher the thermal energy of an object, the higher the temperature.

© 2015 Pearson Education, Inc.

Section 7.3: Energy dissipation

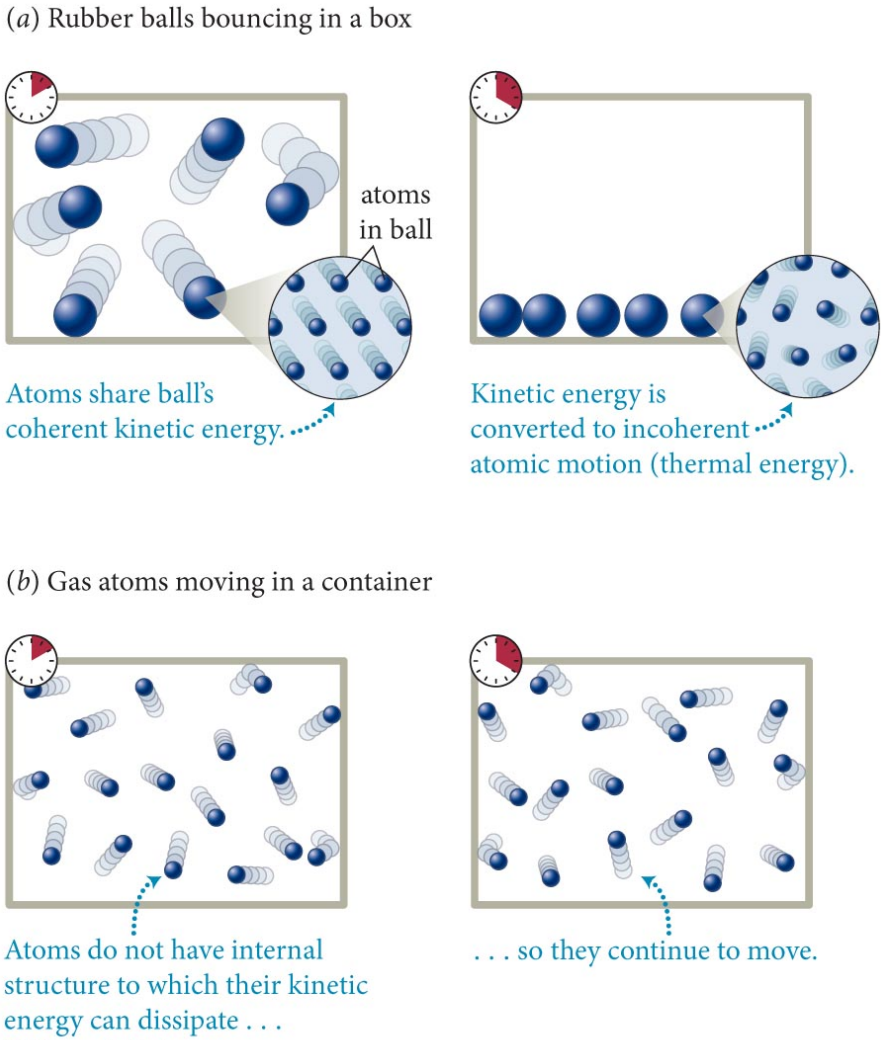

- What happens to the energy once it has become thermal energy?

© 2015 Pearson Education, Inc.

Checkpoint 7.6

7.6 Because of friction, a 0.10-kg hockey puck initially sliding over ice at 8.0 m/s slows down at a constant rate of 1.0 m/s^2 until it comes to a halt.

(a) On separate graphs, sketch the puck's speed and its kinetic energy as functions of time.

(b) To what form of energy is the kinetic energy of the puck converted?

© 2015 Pearson Education, Inc.

7.6

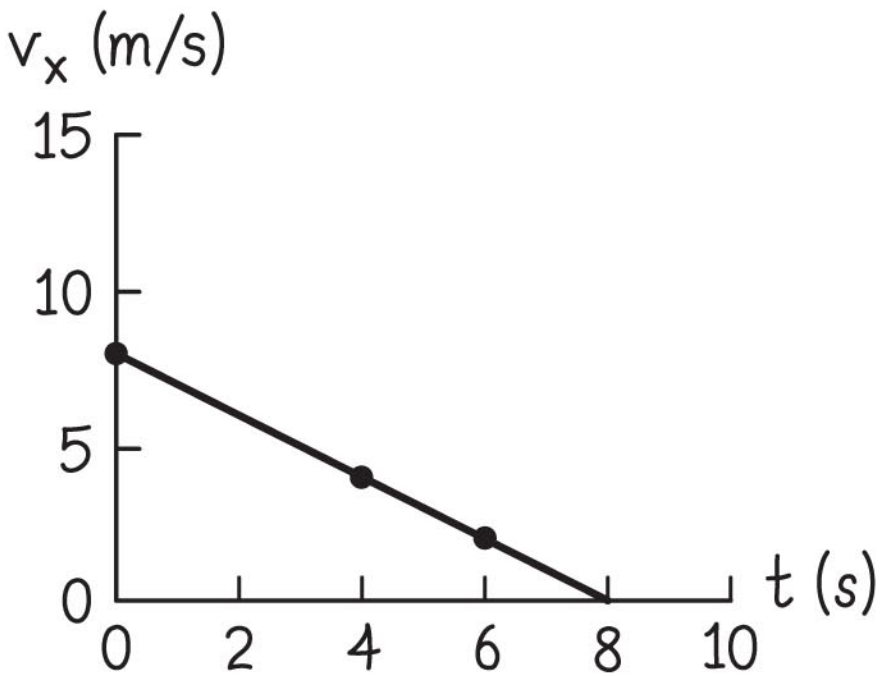

v_i = 8m/s, loses 1m/s per s. Straight line $v(t)$.

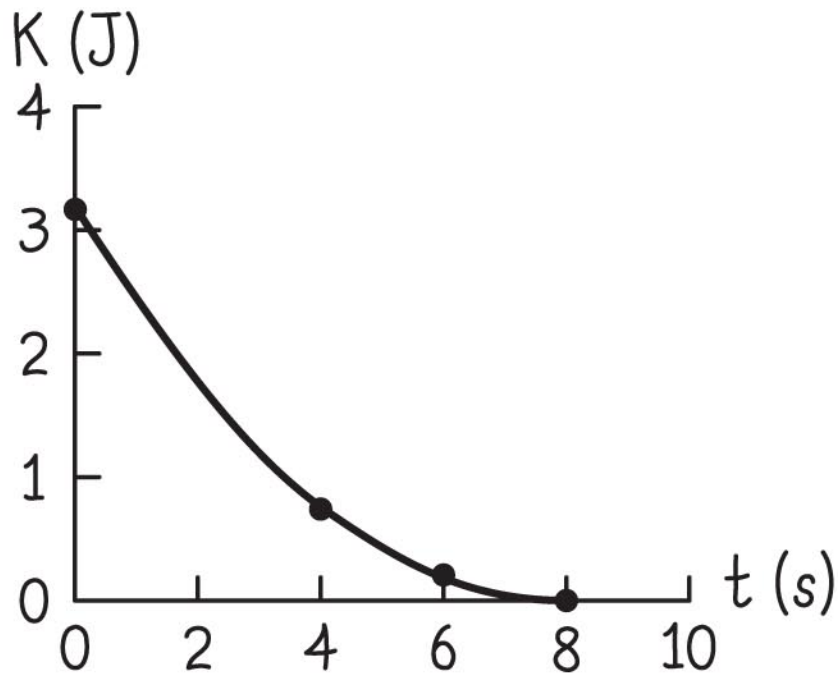

Given v at a few times, find $K = \frac{1}{2}mv^2$

Converted to heat – puck & ice get warmer

© 2015 Pearson Education, Inc.

© 2015 Pearson Education, Inc.

Section 7.4: Source energy

Section Goals

You will learn to

- Define **source energy** as an incoherent energy used to produce other forms of energy.
- Classify the **types of energy** in a process using the kinetic, potential, source, and thermal energies scheme.

© 2015 Pearson Education, Inc.

Section 7.4: Source energy

- Energy obtained from sources such as fossil fuels, nuclear fuels, biomass fuels, water reservoirs, solar radiation, and wind are collectively called **source energy**.
- Broadly speaking, there are four kinds of source energy: *chemical*, *nuclear*, *solar*, and *stored solar energy*.
- To facilitate our accounting of energy, we divide all energy into four categories: kinetic energy K, potential energy U, source energy E_s, and thermal energy E_{th}.

(*a*) The four categories of energy used for energy accounting

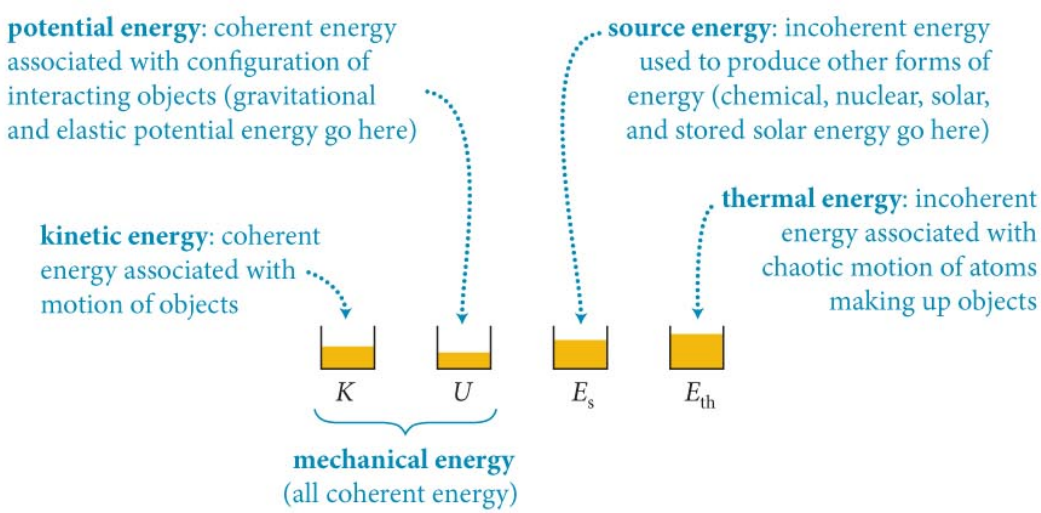

(*b*) In any closed system, the sum of the four categories is constant

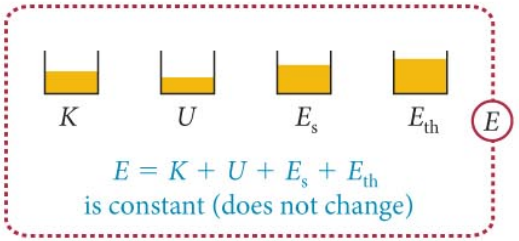

© 2015 Pearson Education, Inc.

Checkpoint 7.7

7.7

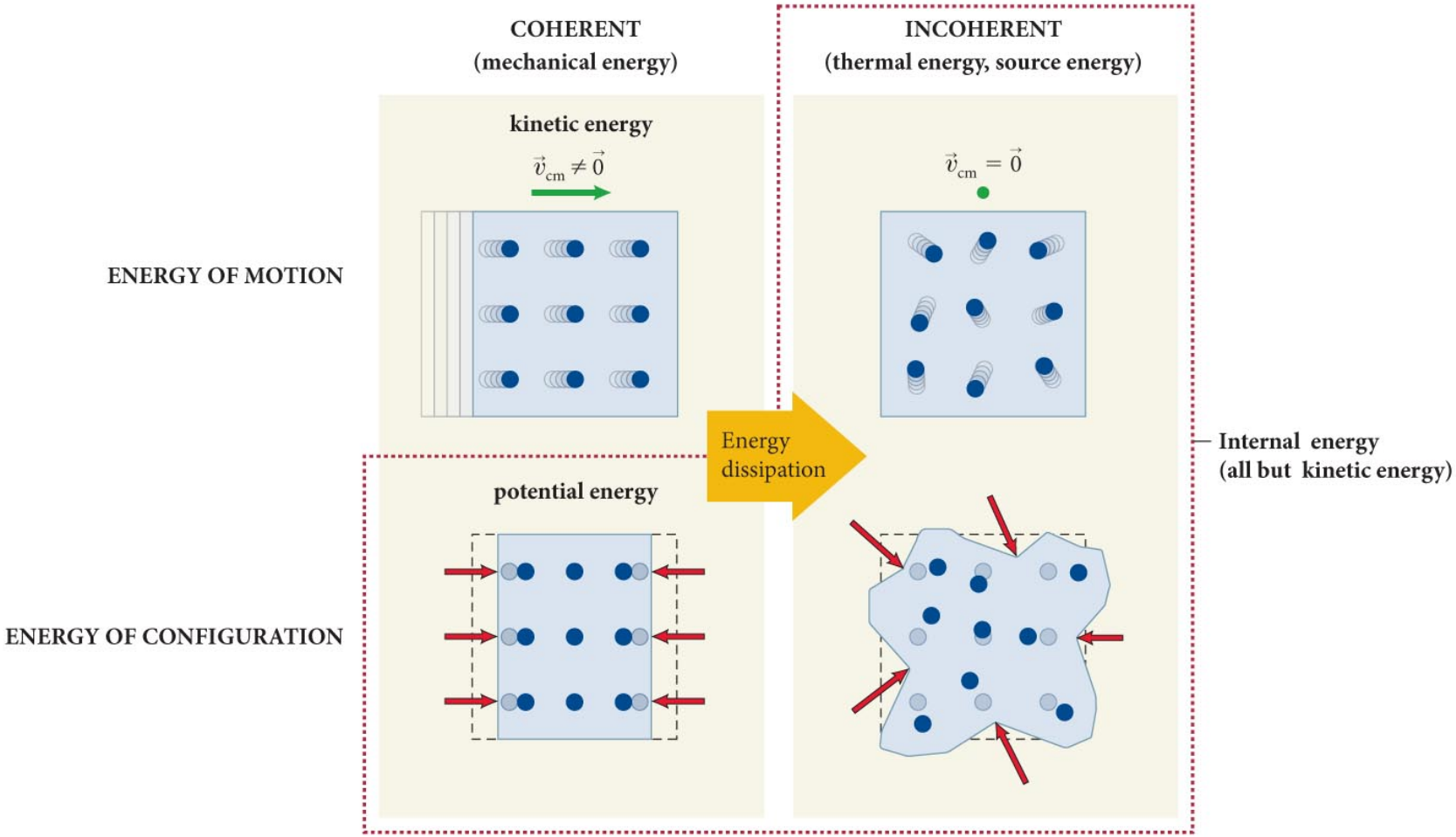

How should chemical energy be classified in Figure 7.10?

© 2015 Pearson Education, Inc.

7.7

Chemical energy – incoherent configuration energy

Configuration because it involves arrangement of atoms

Incoherent because arrangement of molecules and their velocities before reaction & after are random

(Also: you can't make all reaction products move in a single direction and extract coherent KE; violates p conservation at least)

© 2015 Pearson Education, Inc.

Section 7.4: Source energy

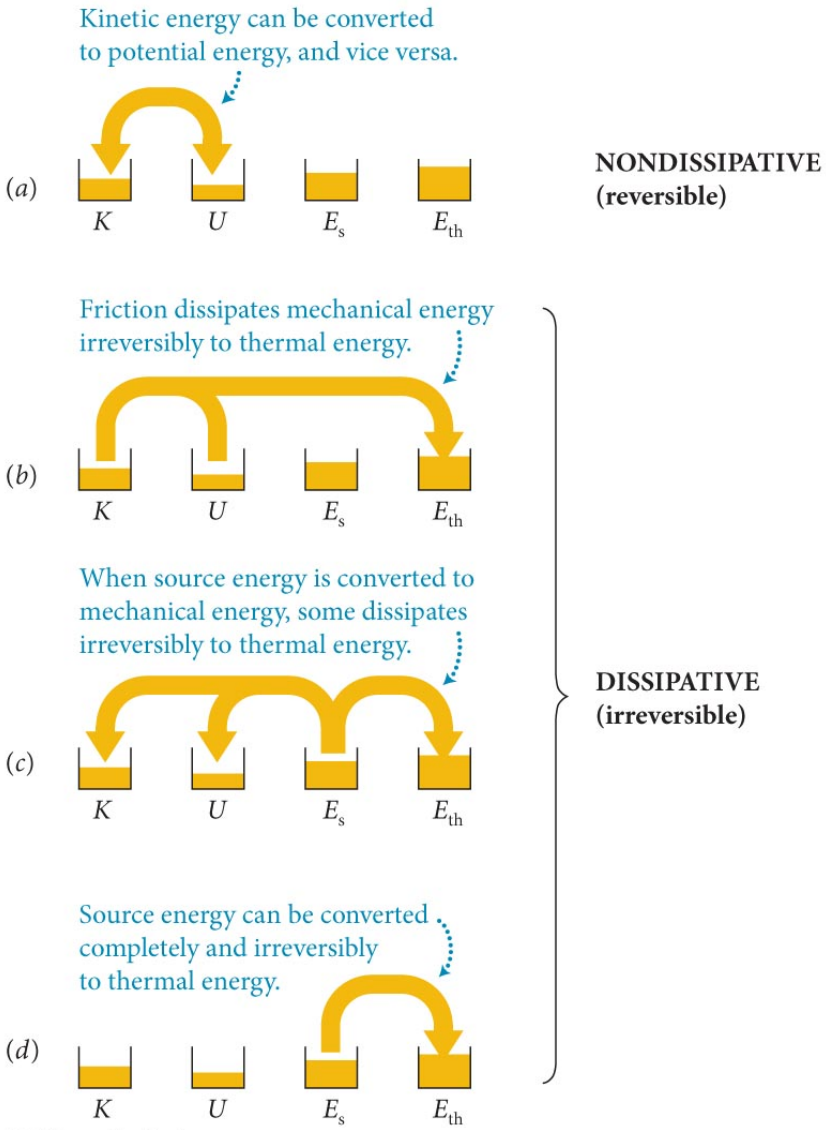

- The figure illustrates various types of energy conversions that can occur.
- Heaters are easy.
- Most everything is a heater, intentionally or not.

© 2015 Pearson Education, Inc.

Section 7.4: Source energy

- Source energy → mechanical with thermal energy dissipated?

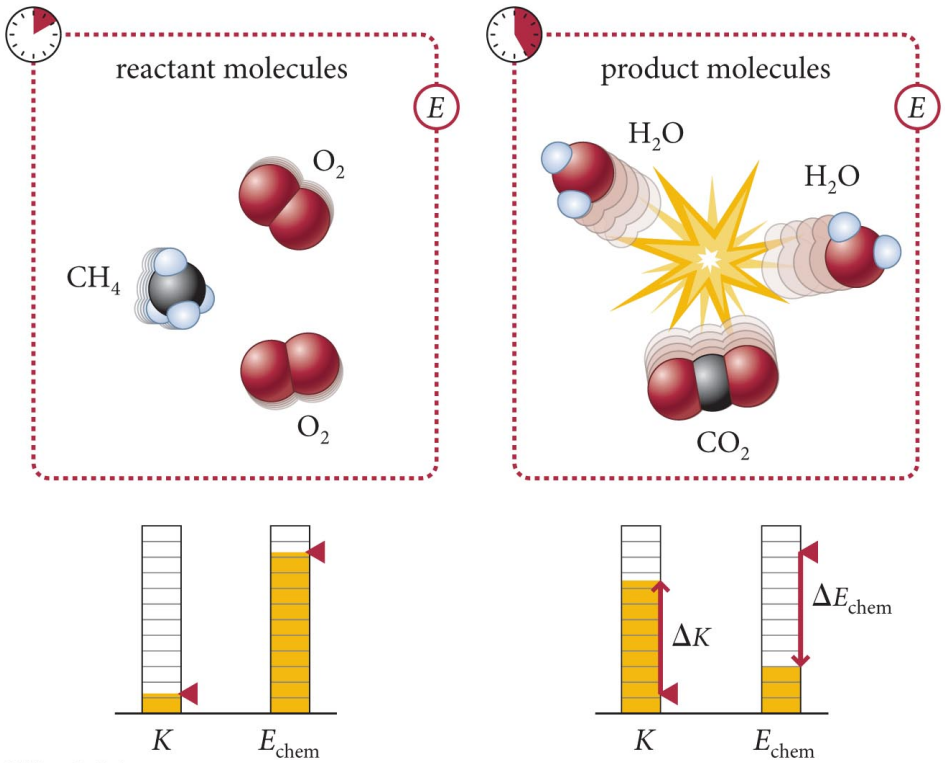

- In a combustion of fuels (methane in this case), some chemical source energy is converted to kinetic energy of the reaction products. Clearly, also incoherent thermal energy.

© 2015 Pearson Education, Inc.

Section 7.4: Source energy

- To determine whether or not an interaction is dissipative, check if the interaction is reversible:
  - **Interactions that cause reversible changes are non-dissipative; those that cause irreversible changes are dissipative.**
  - **If it is reversible, playing it backwards would not look weird**

© 2015 Pearson Education, Inc.

Checkpoint 7.8

7.8 Whenever you leave your room, you diligently turn off the lights to "conserve energy." Your friend tells you that energy is conserved regardless of whether or not your lights are off. Which of you is right?

You are using two different definitions for "conserve." Energy is always conserved, given a closed system. The environmental term means 'use less source energy' (oil, etc).

And your friend knew what you meant.

© 2015 Pearson Education, Inc.

Exercise 7.3

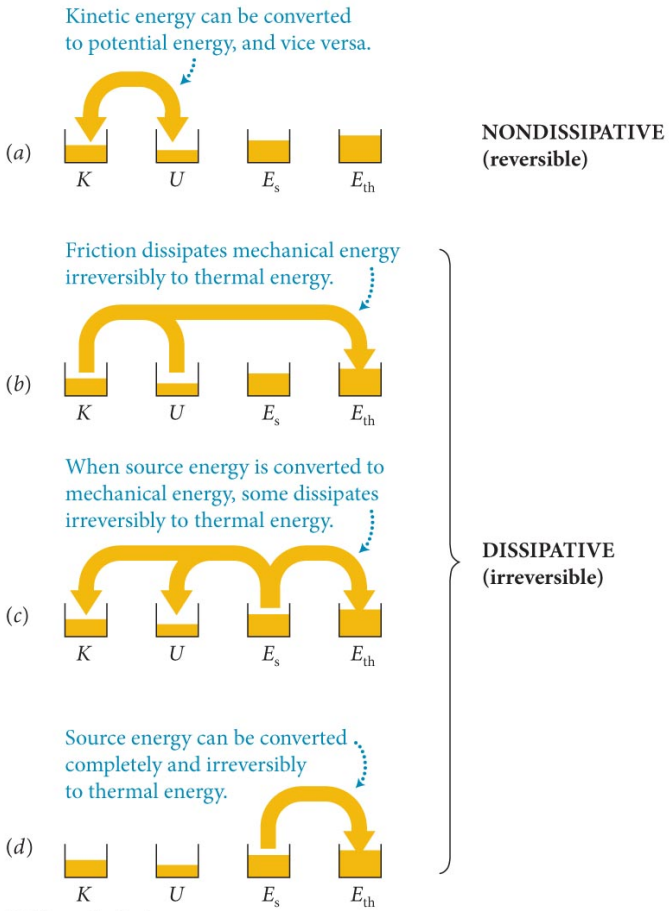

Converting energy

Identify the energy conversions that take place, and classify each according to the processes at right.

(a) A person lifts a suitcase.

(b) A toy suspended from a spring bobs up and down.

(c) A pan of water is brought to a boil on a propane burner.

(d) A cyclist brakes and comes to a stop.

© 2015 Pearson Education, Inc.

Exercise 7.3 Converting energy (cont.)

SOLUTION (*a*) Closed system: person, suitcase, and Earth.

- During lifting, potential energy of the Earth-suitcase system increases and the kinetic energy of the suitcase increases.
- The source energy is supplied by the person doing the lifting, who converts chemical (source) energy from food.

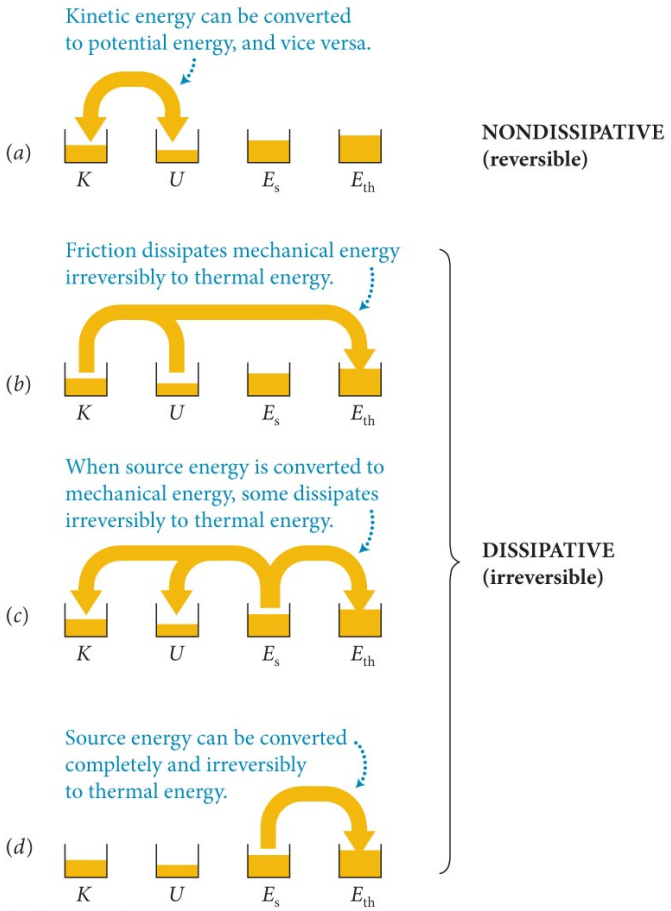

- In the process of converting this source energy, thermal energy is generated (the person gets hot). This process is represented in Figure 7.13c. ✔

© 2015 Pearson Education, Inc.

Exercise 7.3 Converting energy (cont.)

(*b*) Closed system: toy, spring, Earth.

- As the toy bobs, its height changes, its velocity changes, and the configuration of the spring changes.

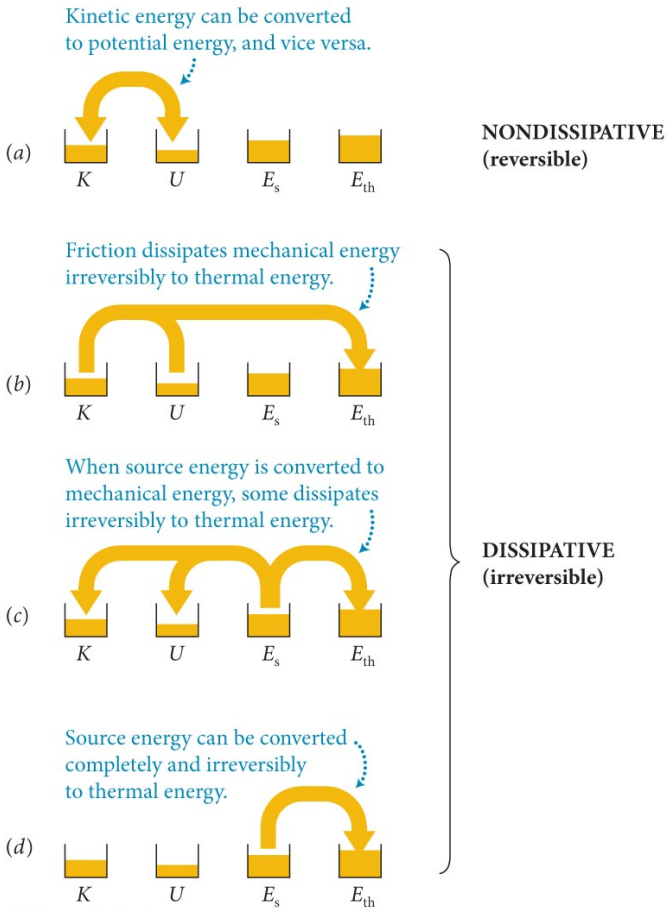

- The bobbing involves conversions of gravitational & elastic potential energy & kinetic energy. This reversible process is represented in Figure 7.13*a*. ✔

© 2015 Pearson Education, Inc.

Exercise 7.3 Converting energy (cont.)

(*c*) Closed system: pan of water and propane tank.

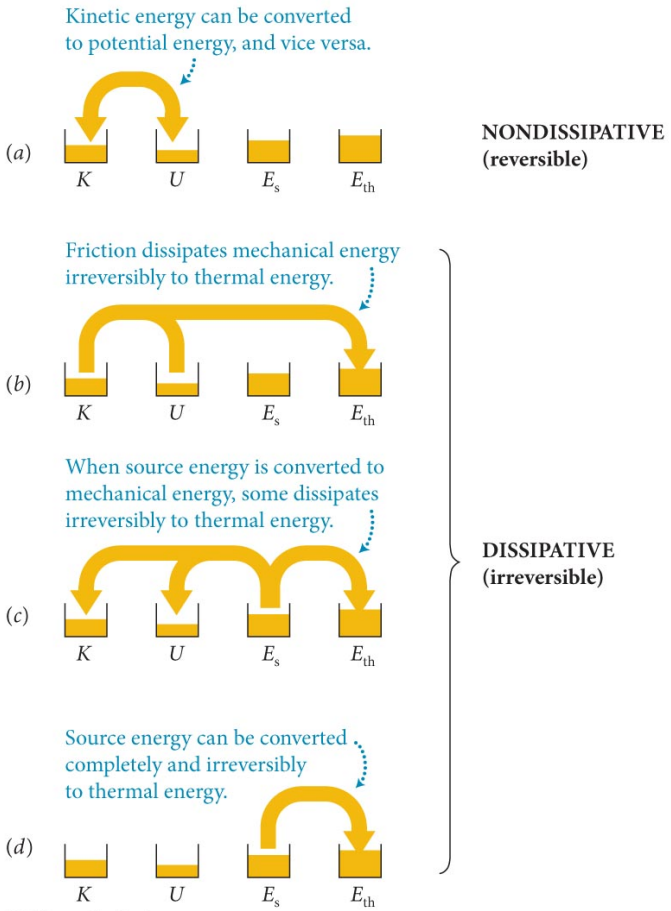

As chemical (source) energy is released by burning the propane, the water is heated and its thermal energy increases. This process is represented in Figure 7.13*d*.✔

© 2015 Pearson Education, Inc.

Exercise 7.3 Converting energy (cont.)

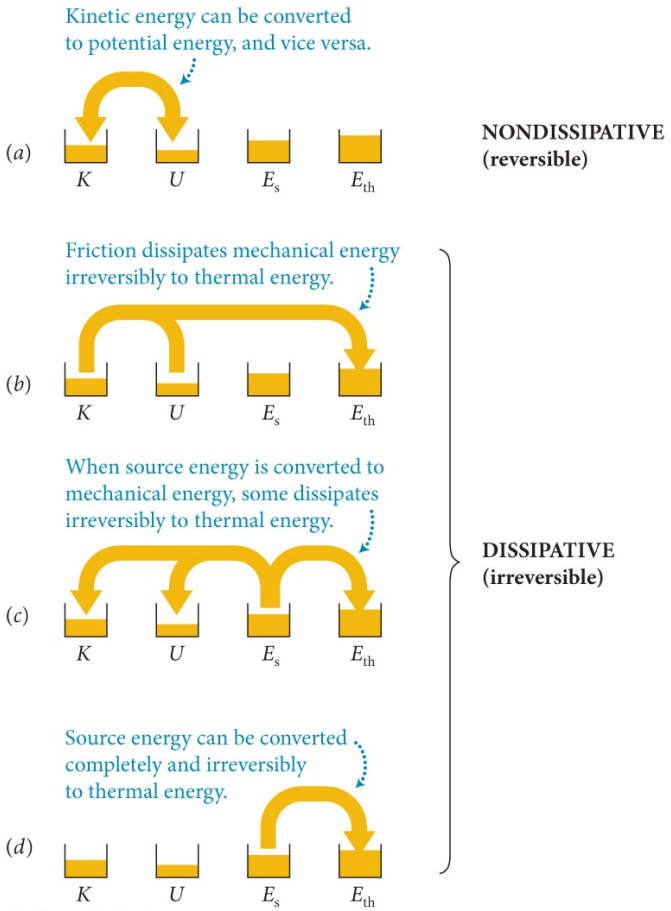

(*d*) Closed system: Earth and cyclist.

During the braking, the bicycle's kinetic energy is converted to thermal energy by friction

(Ignoring the muscle source energy required to pull the brakes)

This process is represented in Figure 7.13*b*.✔

© 2015 Pearson Education, Inc.

Coherent versus incoherent energy

- To get a feel for the different types of energy, let's look at a very ordinary object – a pencil. How many types of energy are (or can be) stored in a pencil?

© 2015 Pearson Education, Inc.

Coherent versus incoherent energy (cont.)

- **Coherent (mechanical) energy:**
  - **Kinetic energy:** If the pencil is at rest on your desk, its kinetic energy is zero. If, however, you throw it across the room, you give it a kinetic energy of about **1 J**.
  - **Potential energy:** To store potential energy in the pencil, you must change its configuration by squeezing or bending it. The pencil, being stiff, does not bend or squeeze easily, and so, if you are lucky, you might be able to store **0.1 J** of elastic potential energy in it before it snaps.

© 2015 Pearson Education, Inc.

Coherent versus incoherent energy (cont.)

- **Incoherent energy:**
  - **Thermal energy:** Thermal energy is the energy associated with the random jiggling of atoms. It is impossible to convert all of this energy to another form
  - Imagine you take the pencil out of a drawer and carry it around in your pocket so that its temperature rises from room temperature to body temperature.
  - This rise in temperature increases its thermal energy by **100 J**. If you could convert this 100 J of thermal energy to kinetic energy, your pencil would be moving at the speed of an airplane!

© 2015 Pearson Education, Inc.

Coherent versus incoherent energy (cont.)

- **Incoherent energy:**
  - **Chemical energy:** Being made of wood, a pencil stores chemical energy, which can easily be released. If you burn the pencil, the wood turns to ashes, and the configuration energy stored in the chemical bonds is converted to thermal energy, which you feel as heat.
  - The energy converted by burning the pencil is **100,000 J**, an amount equal to the kinetic energy of a medium-sized car moving at 35 mi/h.

© 2015 Pearson Education, Inc.

Coherent versus incoherent energy (cont.)

- **Incoherent energy:**
  - **Broken chemical bonds:** If you bend the pencil enough, it breaks. The energy required to break the chemical bonds in the pencil is about **0.001 J**. This amount is only 1% of that 0.1 J of potential energy you added by bending the pencil to just before its breaking point; the remaining 99% ends up as thermal energy: When the pencil snaps, the stress created by the bending is relieved, and the snapping increases the jiggling of the atoms.

© 2015 Pearson Education, Inc.

Coherent versus incoherent energy (cont.)

This comparison of energies makes two important points that are valid more generally.

First, coherent forms of energy are insignificant compared with incoherent forms – most of the energy around us is incoherent.

Second, when energy is dissipated, virtually all of it becomes thermal energy; the incoherent configuration energy associated with deformation, breaking, and abrasion is generally negligible compared to the energies required to cause these changes.

© 2015 Pearson Education, Inc.

Checkpoint 7.9

7.9 For each of the following processes, determine what energy conversion takes place and classify the interaction as dissipative or nondissipative. (Hint: Imagine what you would see if you played each situation in reverse.)

(a) The launching of a ball by expanding a compressed spring

(b) the fall of a ball released a certain height above the ground,

(c) the slowing down of a coasting bicycle

(d) the acceleration of a car.

© 2015 Pearson Education, Inc.

Checkpoint 7.9

7.9 For each of the following processes, determine what energy conversion takes place and classify the interaction as dissipative or nondissipative. (Hint: Imagine what you would see if you played each situation in reverse.)

(a) The launching of a ball by expanding a compressed spring

– reversible → nondissipative

(a) the fall of a ball released a certain height above the ground

– reversible → nondissipative

(b) the slowing down of a coasting bicycle

– slows down by friction, irreversible → dissipative

(c) the acceleration of a car

– combustion, irreversible → dissipative

© 2015 Pearson Education, Inc.

Section 7.4
Question 3

True or false: Dissipative interactions cause reversible changes and nondissipative interactions cause irreversible changes.

1. True
2. False

© 2015 Pearson Education, Inc.

Section 7.4
Question 3

True or false: Dissipative interactions cause reversible changes and nondissipative interactions cause irreversible changes.

1. True
2. ✔ False – exactly backwards

© 2015 Pearson Education, Inc.

PRINCIPLES & PRACTICE OF PHYSICS

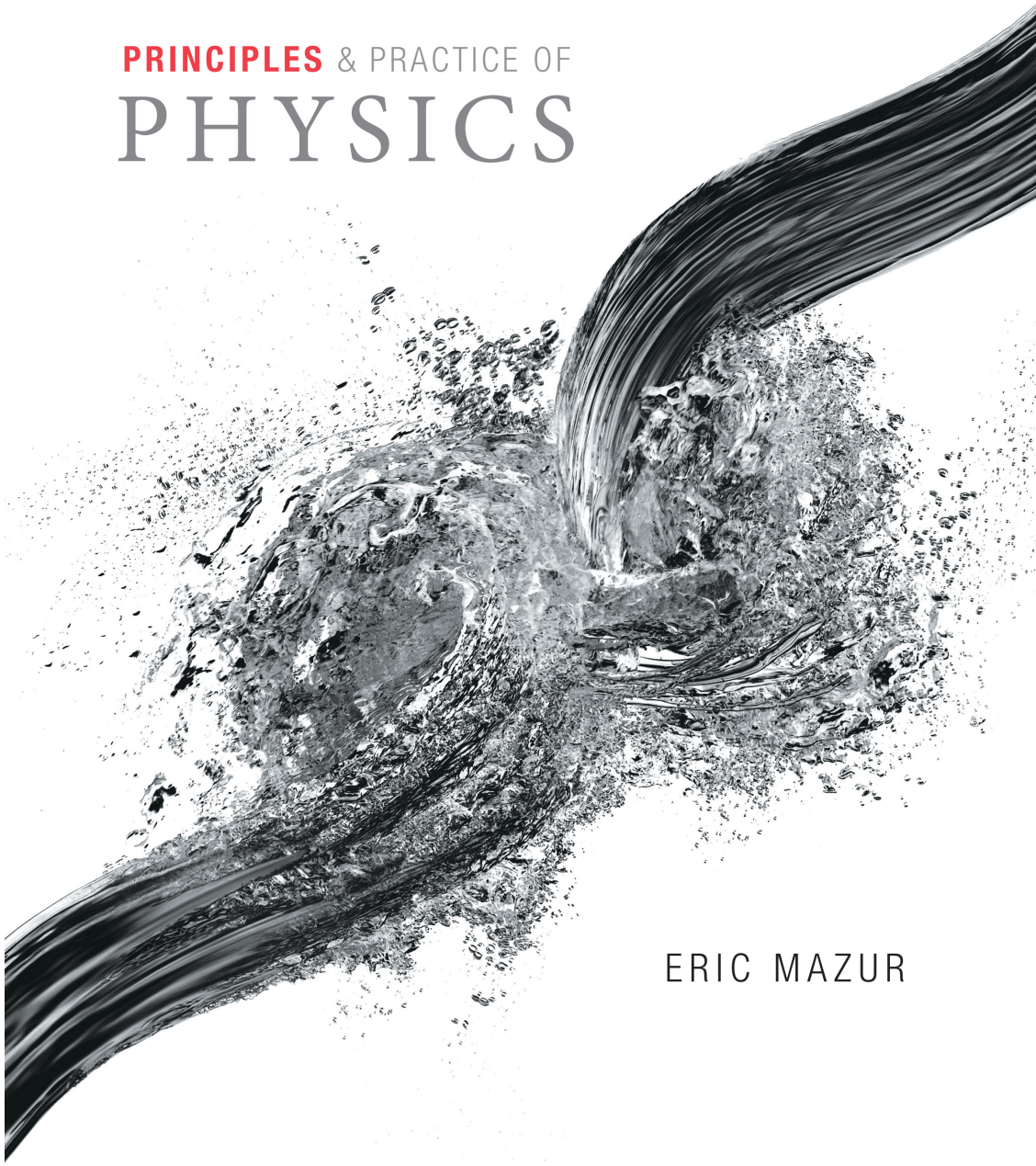

ERIC MAZUR

© 2015 Pearson Education, Inc.

Section 7.5: Interaction range

- Matter can be classified according to its interactions.
- Attributes we give to various types of matter are a way of indicating the types of interactions they take part in.

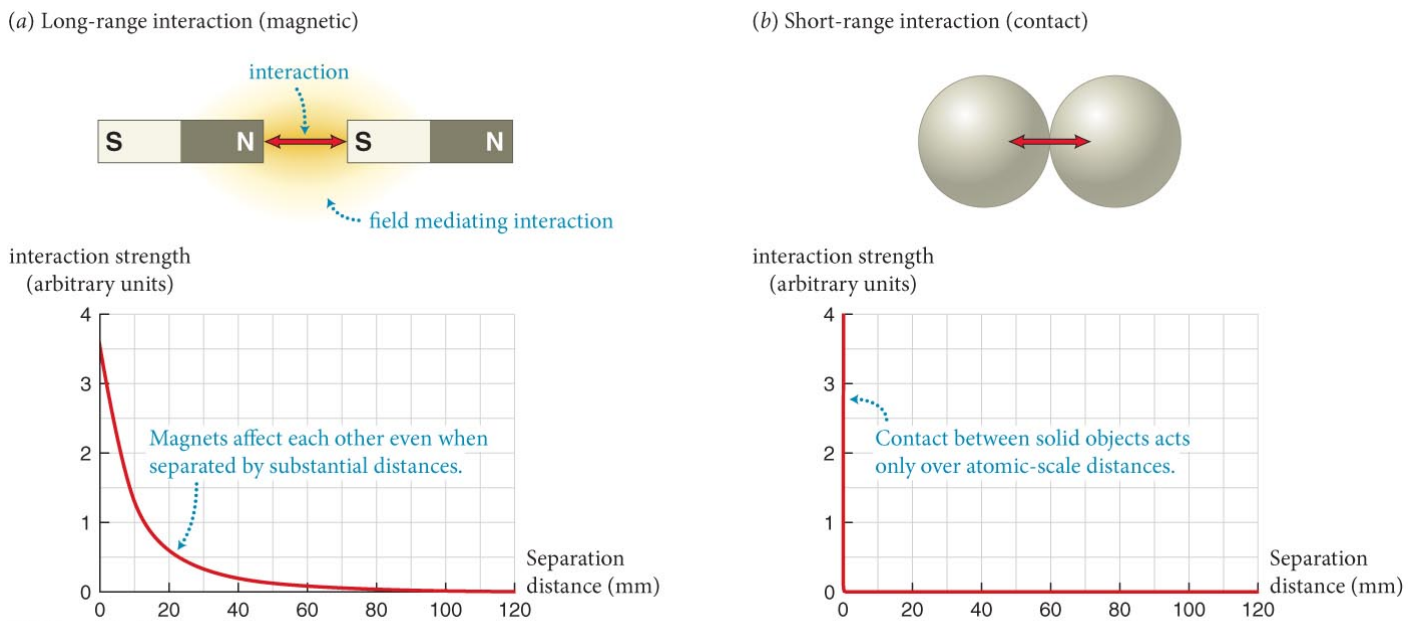

- The strength of any interaction between two objects is a function of the distance separating them, as illustrated in the figure below.

© 2015 Pearson Education, Inc.

Section 7.5: Interaction range

- As seen in the previous slide, the magnetic interactions are said to be long-range because magnets can "feel" each other over large distances.

- In contrast, interaction between two billiard balls is said to be *short-range* because the balls do not interact with each other when they are not "touching."

- *a key distinction is contact vs non-contact interactions*

© 2015 Pearson Education, Inc.

Section 7.5: Interaction range

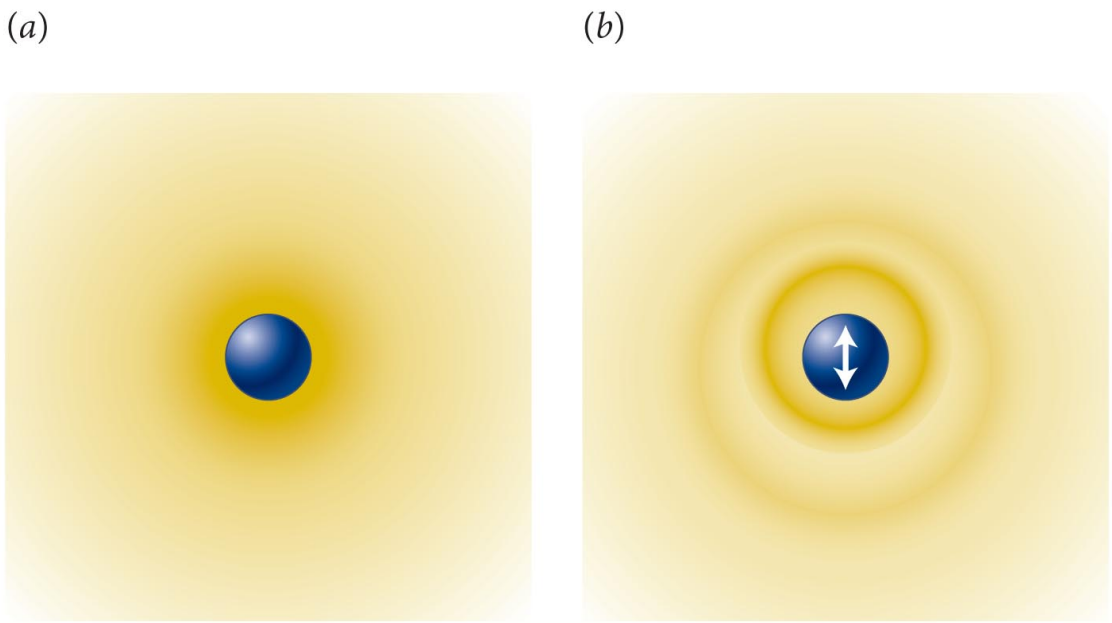

- One model widely used to illustrate long-range interactions is the **field**, shown in the figure below.
  - For example, an electrically charged object has an electric field, and interactions are mediated by these fields.

© 2015 Pearson Education, Inc.

Section 7.5: Interaction range

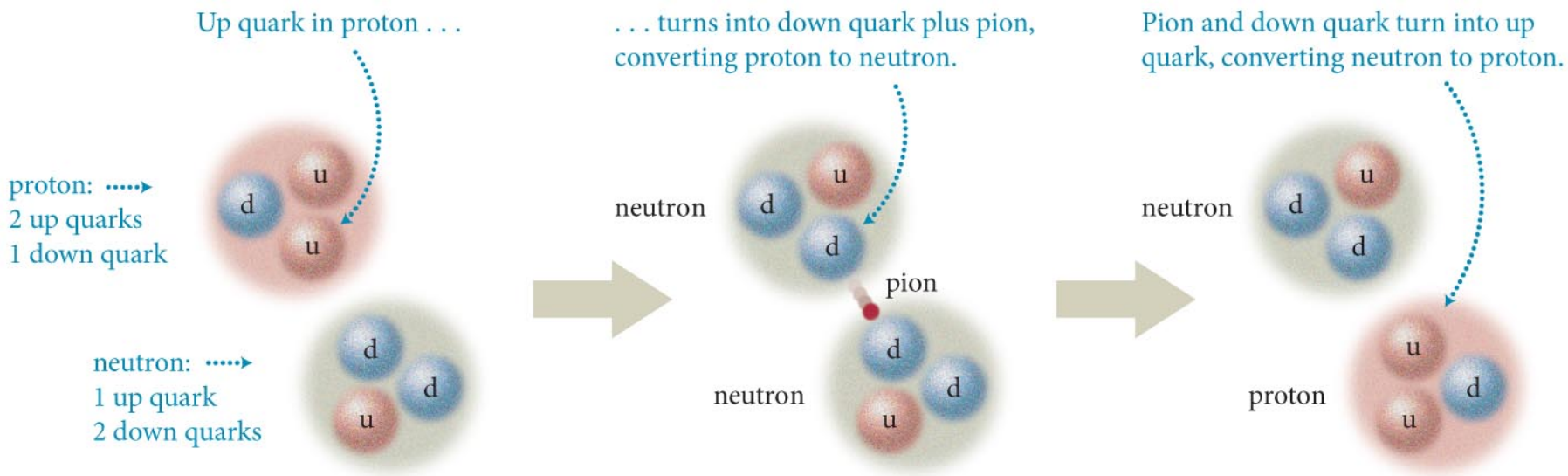

- An alternate model explains interactions in terms of an exchange of fundamental particles called *gauge particles*.
- Mathematically equivalent

© 2015 Pearson Education, Inc.

Section 7.6: Fundamental interactions

- An interaction is **fundamental** if it cannot be explained in terms of other interactions.
- All known interactions can be traced to four fundamental interactions:

Table 7.1 Fundamental Interactions

Type	Required attribute	Relative strength	Range	Gauge particle	Propagation speed
gravitational	mass	1	∞	graviton?	c?
weak	weak charge	10^{25}	10^{-18} m	vector bosons	varies
electromagnetic	electrical charge	10^{36}	∞	photon	c
strong	color charge	10^{38}	10^{-15} m	gluon	c

The relative strength is a measure of the magnitude of the effects of these interactions on two protons separated by about 10^{-15} m. The question marks in the last two columns indicate that the information provided has not yet been verified experimentally. The symbol c represents the speed at which lights travels.

- Dark matter/energy – do we miss one here?

© 2015 Pearson Education, Inc.

Brief overview of the four fundamental interactions

1.

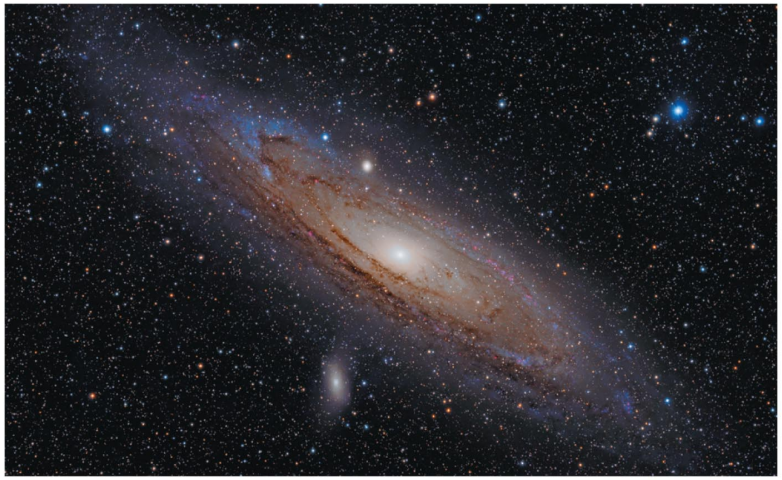

Gravitational interaction:
   - Long-range interaction between all objects that have mass.
   - Probably mediated by a gauge particle called the *graviton* (still undetected, but its basic properties are known).
   - Determines the large-scale structure of the universe.

© 2015 Pearson Education, Inc.

Brief overview of the four fundamental interactions

2.

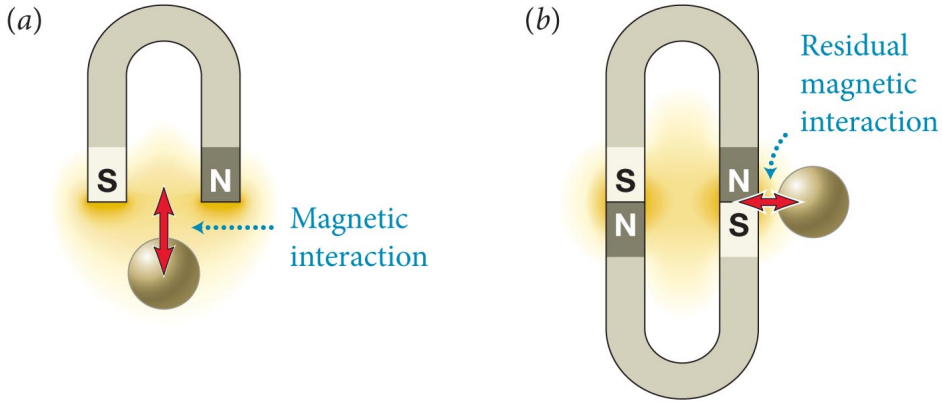

Electromagnetic interaction: Responsible for most of what happens around us.
   - Responsible for the structure of atoms and molecules, for all chemical and biological processes, for repulsive interactions between objects such as a bat and a ball, and for light and other electromagnetic interactions.
   - Long-range interaction mediated by a gauge particle called the *photon*.

© 2015 Pearson Education, Inc.

Section 7.5: Interaction range

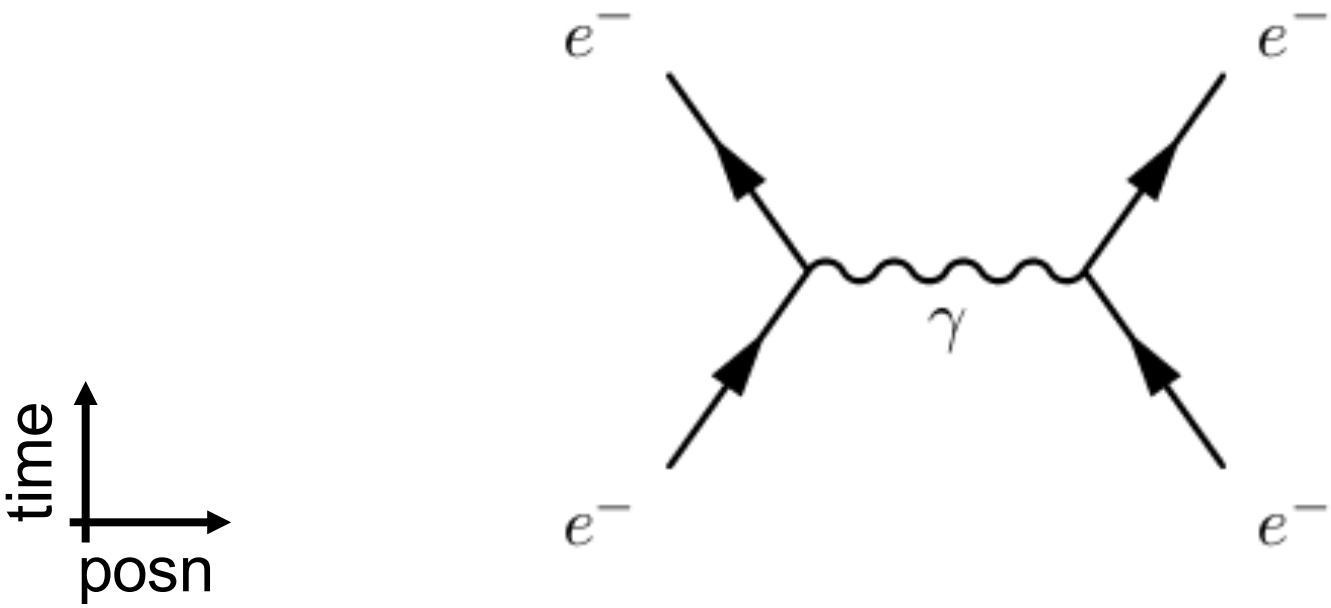

- Two electrons repel each other by exchanging a photon
- Both recoil, repulsive interaction
- Equivalent to field approach (ph106)

http://sciencevspseudoscience.files.wordpress.com/2011/12/moller_feynman_tree.png?w=500

© 2015 Pearson Education, Inc.

Brief overview of the four fundamental interactions

3.

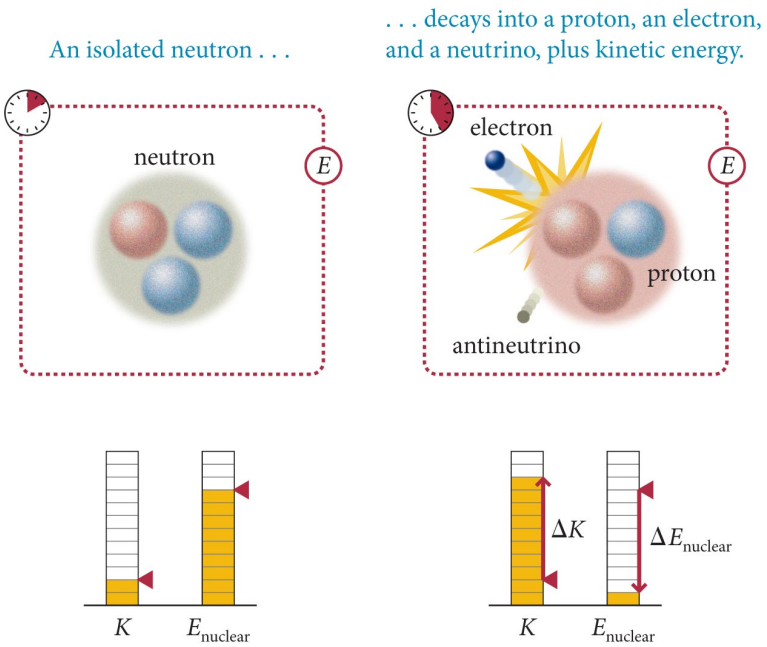

Weak interaction: Responsible for some radioactive decay processes and for converting hydrogen to helium in stars.
   - Acts inside the nucleus of atoms between subatomic particles that carry an attribute called *weak charge*.
   - Mediated by gauge particles called *vector bosons*.

© 2015 Pearson Education, Inc.

Brief overview of the four fundamental interactions

4. **Strong interaction**: Acts between quarks, which are the building blacks of protons and neutrons, and other particles.
   - The attribute required for this interaction is called *color charge*.
   - Mediated by a gauge particles called *gluons*.
   - Responsible for holding the nucleus of an atom together.

© 2015 Pearson Education, Inc.

Section 7.6: Fundamental interactions

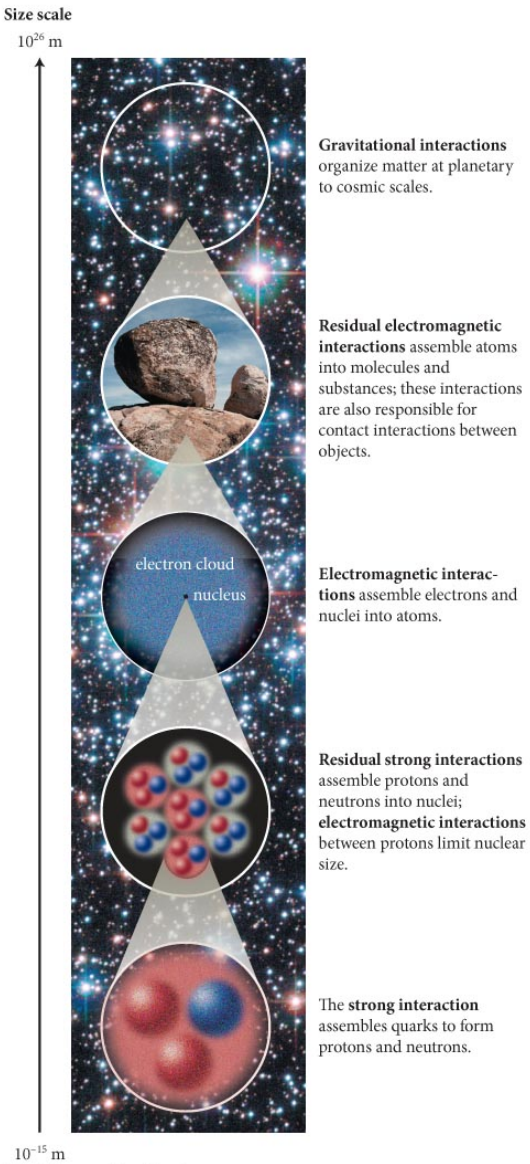

Gravitational interactions organize matter at planetary to cosmic scales.

Residual electromagnetic interactions assemble atoms into molecules and substances; these interactions are also responsible for contact interactions between objects.

Electromagnetic interac-tions assemble electrons and nuclei into atoms.

Residual strong interactions assemble protons and neutrons into nuclei; **electromagnetic interactions** between protons limit nuclear size.

The **strong interaction** assembles quarks to form protons and neutrons.

© 2015 Pearson Education, Inc.

Section 7.6
Question 4

Which fundamental interaction exerts the most control (*a*) in chemical processes and (*b*) in biological processes?

1. Electromagnetic, gravitational respectively
2. Gravitational, electromagnetic respectively
3. Electromagnetic, electrostatic respectively
4. Gravitational, gravitational respectively

© 2015 Pearson Education, Inc.

Section 7.6
Question 4

Which fundamental interaction exerts the most control (*a*) in chemical processes and (*b*) in biological processes?

1. Electromagnetic, gravitational respectively
2. Gravitational, electromagnetic respectively
3. ✔ Electromagnetic, electrostatic respectively
4. Gravitational, gravitational respectively

hint: gravity is basically irrelevant

© 2015 Pearson Education, Inc.

Section 7.6
Question 5

The strength of the gravitational interaction is minuscule compared with the strength of the electromagnetic interaction. Yet we can study the interactions of most ordinary objects without considering electromagnetic interactions, while it is essential that we include gravitational interactions. This is because

1. electromagnetic interactions occur only in atoms, molecules, and subatomic particles.
2. most ordinary matter is electrically neutral.
3. atoms, molecules, and subatomic particles have no mass.
4. None of the above.

© 2015 Pearson Education, Inc.

Section 7.6
Question 5

The strength of the gravitational interaction is minuscule compared with the strength of the electromagnetic interaction. Yet we can study the interactions of most ordinary objects without considering electromagnetic interactions, while it is essential that we include gravitational interactions. This is because

1. electromagnetic interactions occur only in atoms, molecules, and subatomic particles.
2. ✔ most ordinary matter is electrically neutral.
3. atoms, molecules, and subatomic particles have no mass.
4. None of the above.

© 2015 Pearson Education, Inc.

Quantitative Tools

© 2015 Pearson Education, Inc.

Section 7.7: Interactions and accelerations

- Now let us prove the relationship between accelerations and inertia of interacting objects that we saw in section 7.1:
  - Momentum conservation requires that the momentum of an isolated two-object system remains constant during an interaction:

$$\Delta\vec{p}_1 = -\Delta\vec{p}_2$$

  - If the time-interval of the interaction is Δt, then we can write

$$\frac{\Delta\vec{p}_1}{\Delta t} = -\frac{\Delta\vec{p}_2}{\Delta t}$$

  - If the inertias of the two objects are m_1 and m_2, we have

$$\frac{m_1\Delta\vec{\upsilon}_1}{\Delta t} = -\frac{m_2\Delta\vec{\upsilon}_2}{\Delta t}$$

© 2015 Pearson Education, Inc.

Section 7.7: Interactions and accelerations

- Using the definition of acceleration,

$$\lim_{\Delta t \to 0} \frac{\Delta v_x}{\Delta t} \equiv a_x$$

- We can then rewrite Equation 7.3 as

$$m_1 a_{1x} = -m_2 a_{2x}$$

- Rearranging the previous equation, we get

$$\frac{a_{1x}}{a_{2x}} = -\frac{m_2}{m_1}$$

- This relationship between the accelerations of two interacting objects of constant inertia holds for all interactions in an isolated two-object system.

© 2015 Pearson Education, Inc.

Checkpoint 7.11

7.11 A 1000-kg compact car and a 2000-kg van, each traveling at 25 m/s, collide head-on and remain locked together after the collision, which lasts 0.20 s.

(*a*) According to Eq. 7.6, their accelerations during the collision are unequal (*ma* is the same for both). How can this be if both initially have the same speed and the time interval during which the collision takes place is the same amount of time for both?

(*b*) Calculate the average acceleration in the direction of travel experienced by each vehicle during the collision.

$$\frac{a_{1x}}{a_{2x}} = -\frac{m_2}{m_1}$$

© 2015 Pearson Education, Inc.

Checkpoint 7.11

7.11 (*a*) According to Eq. 7.6, their accelerations during the collision are unequal. How can this be if both initially have the same speed and the time interval during which the collision takes place is the same amount of time for both?

They have the same initial velocity, but don't have the same change in velocity – the car changes its velocity more.

© 2015 Pearson Education, Inc.

Checkpoint 7.11

7.11 (*b*) Calculate the average acceleration in the direction of travel experienced by each vehicle during the collision.

purely inelastic:

$v_c = -25$ m/s

$v_v = +25$ m/s

$m_v v_v + m_c v_c = (m_v + m_c) v_f$ first find final velocity

$v_f = (m_v v_v - m_c v_c)/(m_v + m_c) = +8.33$ m/s

$a_c = (v_f - v_c)/\Delta t = -170$ m/s^2 now acceleration

$a_v = (v_f - v_v)/\Delta t = +83$ m/s^2

© 2015 Pearson Education, Inc.

Section 7.7
Question 6

How are the acceleration and inertia of an object 1 related to the acceleration and inertia of an object 2 when the objects collide (*a*) elastically and (*b*) inelastically?

1. Directly proportional, directly proportional
2. Directly proportional, inversely proportional
3. Inversely proportional, directly proportional
4. Inversely proportional, inversely proportional

© 2015 Pearson Education, Inc.

Section 7.7
Question 6

How are the acceleration and inertia of an object 1 related to the acceleration and inertia of an object 2 when the objects collide (*a*) elastically and (*b*) inelastically?

1. Directly proportional, directly proportional
2. Directly proportional, inversely proportional
3. Inversely proportional, directly proportional
4. ✔ Inversely proportional, inversely proportional

$m_1 a_{1x} = -m_2 a_{2x}$ still holds in either case

© 2015 Pearson Education, Inc.

Section 7.8: Nondissipative interactions

- Using the four categories of energy introduced in the previous section, we can write conservation of energy of any closed system as

$$\Delta E = \Delta K + \Delta U + \Delta E_s + \Delta E_{th} = 0 \text{ (closed system)}$$

- For nondissipative systems, $\Delta E_S = 0$ and $\Delta E_{th} = 0$.
- If we introduce mechanical energy of a system as $E_{mech} = K + U$, we can write

$$\Delta E_{mech} = 0 \text{ (closed system, nondissipative interaction)}$$

© 2015 Pearson Education, Inc.

Section 7.8: Nondissipative interactions

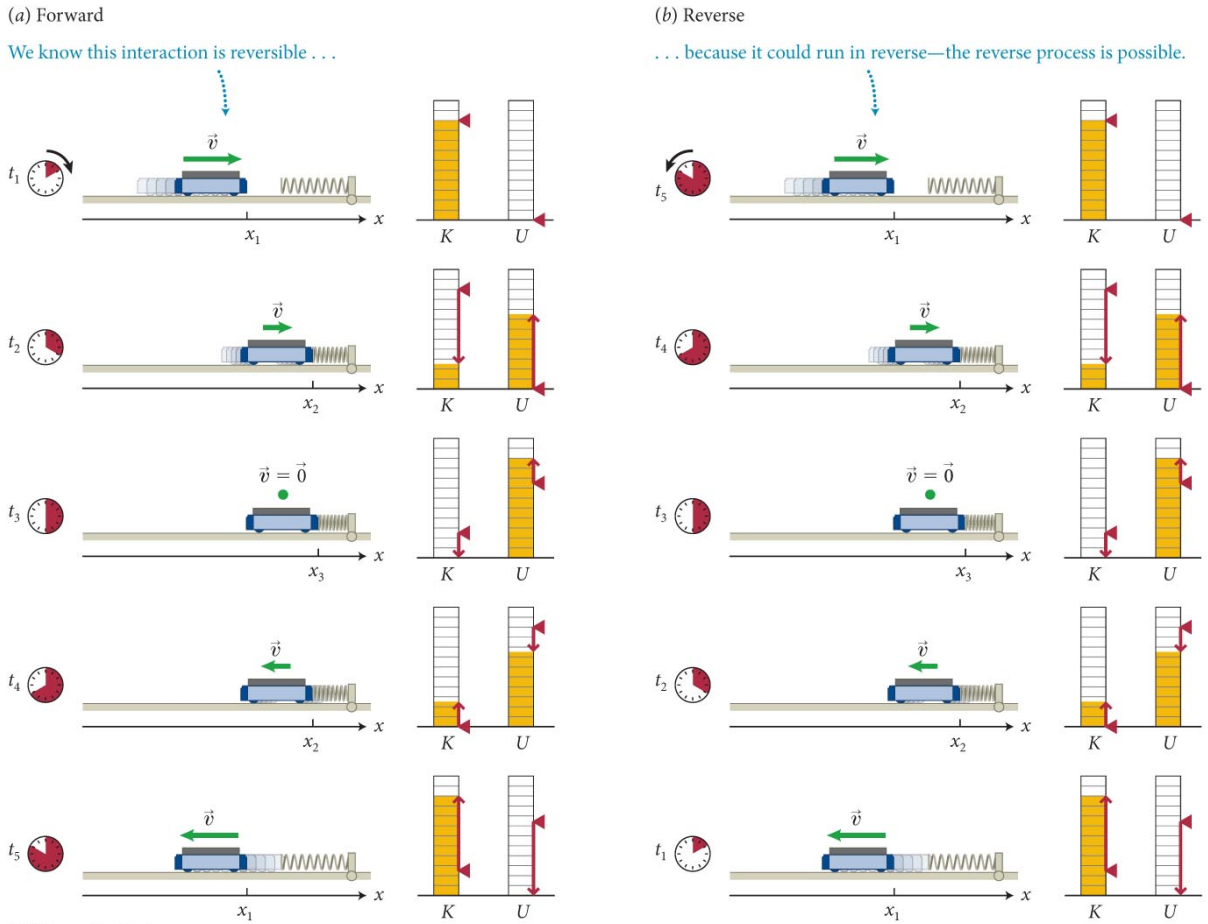

- Consider the nondissipative interaction shown in the figure below.

© 2015 Pearson Education, Inc.

Section 7.8: Nondissipative interactions

- The interaction between the cart and Earth is nondissipative (reversible), and no changes occur
- K_{Earth} does not change, and we have no source energy,

$$\Delta K_{\text{cart}} = -\Delta U_{\text{spring}}$$

where U_{spring} is the elastic potential energy associated with the shape of the spring.

- U_{spring} has a definite value at each position x of the end of the spring.
- More generally, the potential energy of any system depends only on position

$$U = U(x)$$

© 2015 Pearson Education, Inc.

Example 7.4 Path independence of change in potential energy

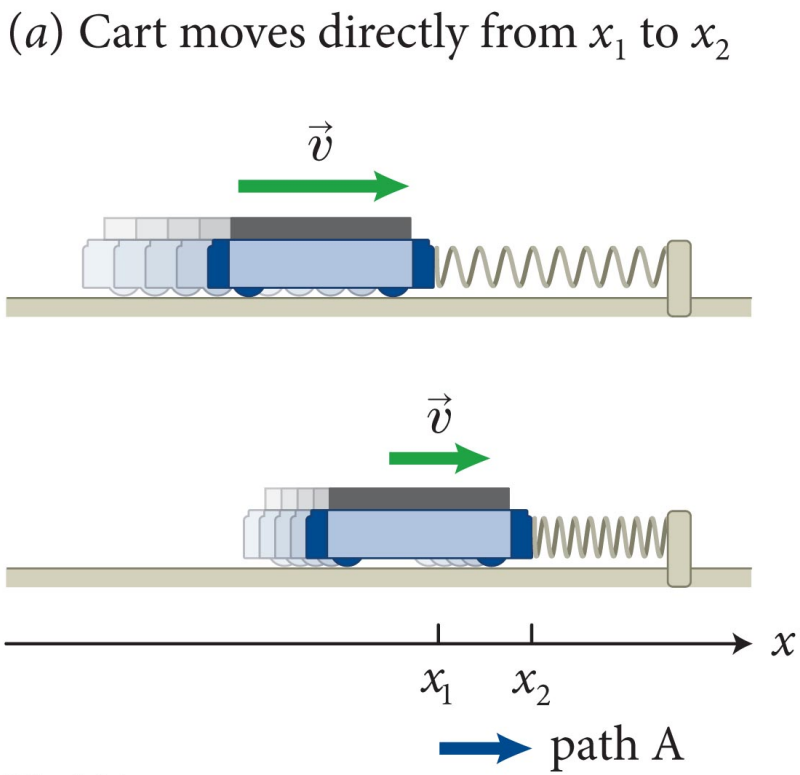

Figure 7.26 shows a cart striking a spring. In Figure 7.26*a*, consider the motion of the cart along the direct path from the initial position x_1 , which is the position at which the cart makes initial contact with the free end of the spring, to the position x_2 (path A).

© 2015 Pearson Education, Inc.

Example 7.4 Path independence of change in potential energy (cont.)

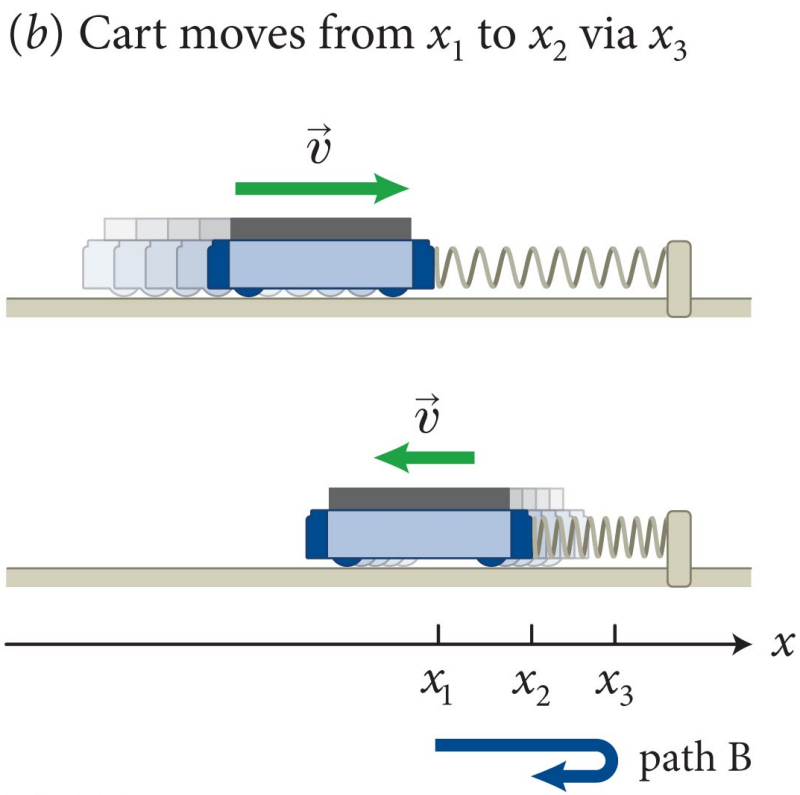

In Figure 7.26*b*, consider the motion along the path from x_1 to the position of maximum compression x_3 and then back to x_2 (path B). Show that the change in the cart's kinetic energy is the same for both paths if the interaction caused by the spring is reversible.

© 2015 Pearson Education, Inc.

Example 7.4 Path independence of change in potential energy (cont.)

❶ GETTING STARTED As the cart moves from x_1 to x_2 along path A, the spring is compressed and the cart's kinetic energy steadily decreases.

Along path B, the spring is first compressed and the cart comes to a stop at x_3. The spring then expands, accelerating the cart back to x_2. To solve this problem, I'll consider the closed system made up of the cart, the spring, and Earth.

© 2015 Pearson Education, Inc.

Example 7.4 Path independence of change in potential energy (cont.)

❷ DEVISE PLAN If the change in the elastic potential energy of the spring is the same along both paths, then the change in the kinetic energy of the cart must also be the same along both paths.

First determine the change in potential energy between the initial and final positions of path A, then do the same between the initial and final positions of the two parts of path B.

© 2015 Pearson Education, Inc.

Example 7.4 Path independence of change in potential energy (cont.)

❸ EXECUTE PLAN Because the potential energy associated with a reversible interaction is a function of x only (Eq. 7.12), the change in elastic potential energy along path A is

$$\Delta U_{\text{path A}} = U_{\text{f}} - U_{\text{i}} = U(x_2) - U(x_1)$$

© 2015 Pearson Education, Inc.

Example 7.4 Path independence of change in potential energy (cont.)

❸ EXECUTE PLAN Along path B I have two contributions to ΔU_{spring}: an increase in U from x_1 to x_3 and a decrease from x_3 to x_2:

$$\begin{aligned}\Delta U_{\text{path B}} &= \Delta U_{13} + \Delta U_{32} \\ &= [U(x_3) - U(x_1)] + [U(x_2) - U(x_3)] \\ &= U(x_2) - U(x_1) = \Delta U_{\text{path A}}. \checkmark\end{aligned}$$

So, the change in the cart's kinetic energy is the same for both paths.

© 2015 Pearson Education, Inc.

Example 7.4 Path independence of change in potential energy (cont.)

❹ EVALUATE RESULT The change in the cart's kinetic energy is independent of the path joining x_1 and x_2 even though the cart ends up moving in opposite directions along the two paths.

This is because the change in potential energy ΔU_{12} depends only on the coordinates x_1 and x_2.

In fact, this is a *necessary condition* for potential energy.

© 2015 Pearson Education, Inc.

Checkpoint 7.13

7.13 By the same logic, the change in potential energy for any closed path (round trip) must be zero!

Potential energy must depend only on coordinates to be well-defined. Implies reversibility, non-dissipative interaction.

Given this, closed paths give no change.

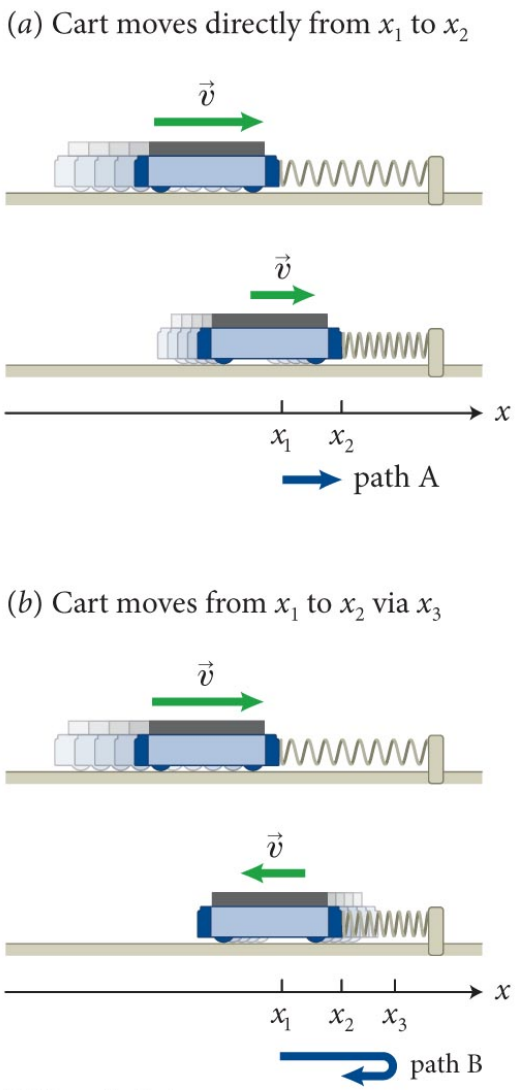

Some interactions don't have potential energy – e.g., friction (path-dependent, round trip doesn't bring back original state)

© 2015 Pearson Education, Inc.

Section 7.8: Nondissipative interactions

- The fact that potential energy is a unique function of position leads to a very important point:

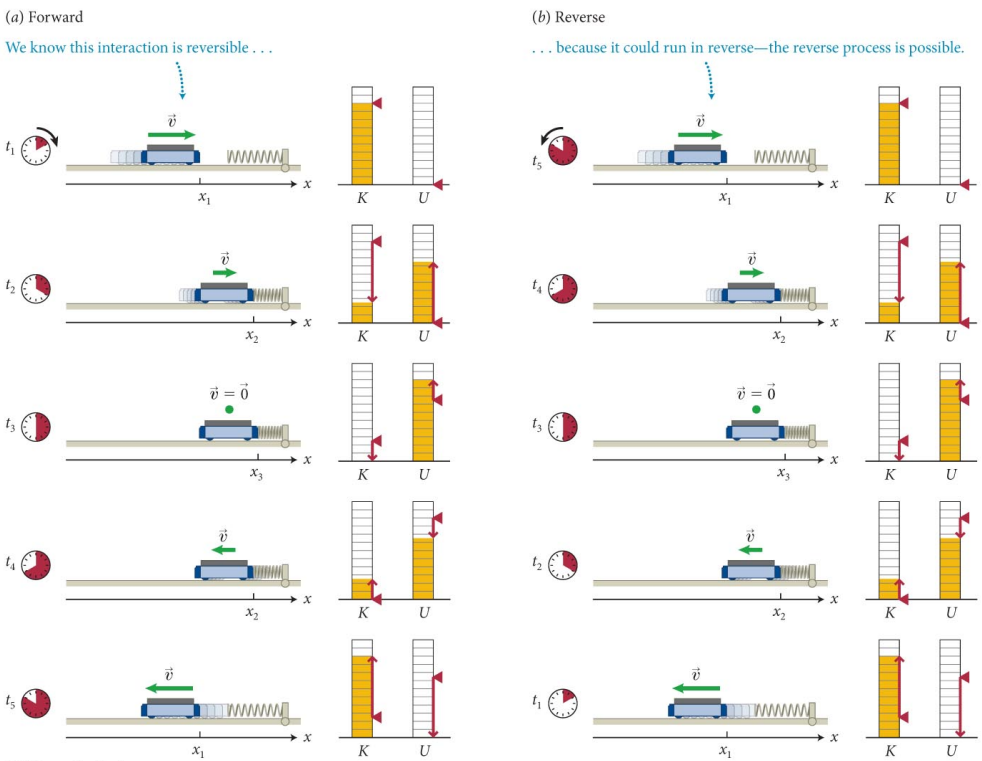

  - For an example, consider a closed system with the potential energy function $U(x)$, as shown.
  - We can state in general that:
    - **The parts of any closed system always tend to accelerate in the direction that lowers the system's potential energy.**

Nature doesn't want *potential* energy, it wants to use all of it.

Checkpoint 7.14

7.14 Consider a ball launched upward. Verify that its acceleration points in the direction that lowers the gravitational potential energy of the Earth-ball system.

© 2015 Pearson Education, Inc.

Section 7.9: Potential energy near Earth's surface

Section Goals

You will learn how to

- Calculate the **gravitational potential energy** of an object near Earth's surface.
- Demonstrate that the change in gravitational potential energy for an object near Earth between two points is **independent of the path** connecting the points.

© 2015 Pearson Education, Inc.

Section 7.9: Potential energy near Earth's surface

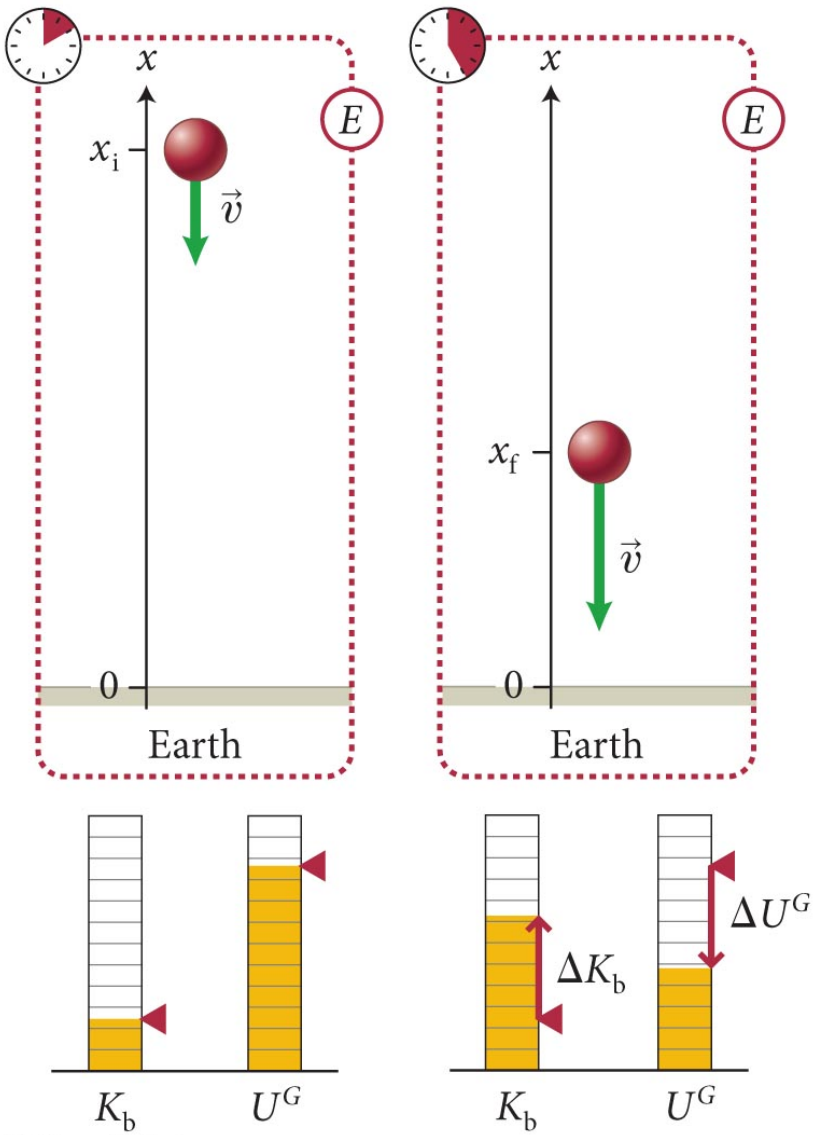

- Free-falling objects near Earth's surface fall with an acceleration $g = 9.8\ \text{m/s}^2$.
- The gravitational interaction is nondissipative
- Given $\Delta K_{\text{Earth}} = 0$, we can write energy conservation as

$$\Delta U^G + \Delta K_b = 0$$

where ΔU^G is the change in gravitational potential energy of Earth-ball system, and ΔK_b is the change in the ball's kinetic energy.

© 2015 Pearson Education, Inc.

Section 7.9: Potential energy near Earth's surface

- Recall our 'no time' equation

$$x_f - x_i = -\frac{v_f^2 - v_i^2}{2g}$$

- Multiply both sides by $m_b g$ and rearrange

$$m_b g\,(x_f - x_i) + \frac{1}{2} m_b \left(v_f^2 - v_i^2\right) = 0$$

- The second term above is ΔK_b, and so from the energy conservation law, the first term must be ΔU^G.
- Therefore, the change in gravitational potential energy is

$$\Delta U^G = mg\Delta x$$

- Expanding,

$$\Delta U^G = U_f^G - U_i^G = mg(x_f - x_i) = mgx_f - mgx_i$$

© 2015 Pearson Education, Inc.

Section 7.9: Potential energy near Earth's surface

$$\Delta U^G = U_f^G - U_i^G = mg(x_f - x_i) = mgx_f - mgx_i$$

- Comparing terms, we can conclude that the gravitational potential energy of the Earth-object system near Earth's surface is

$$U^G(x) = mgx \text{ (near Earth's surface)}$$

- Implies we need to choose a zero/reference height!
- Only *changes* in U are measureable (choice of zero is arbitrary)

© 2015 Pearson Education, Inc.

Checkpoint 7.15

7.15 Suppose you raise this book (inertia $m = 3.4$ kg) from the floor to your desk, 1.0 m above the floor.

(a) Does the gravitational potential energy of the Earth-book system increase or decrease?

(b) By how much?

(c) Conservation of energy requires that this change in potential energy be compensated for by a change in energy somewhere in the universe. Where?

© 2015 Pearson Education, Inc.

Checkpoint 7.15

7.15 Suppose you raise this book (inertia $m = 3.4$ kg) from the floor to your desk, 1.0 m above the floor.

(a) Does the gravitational potential energy of the Earth-book system increase or decrease? increases

(b) By how much? $\Delta U^G = mgh = 33\text{J}$

(c) Conservation of energy requires that this change in potential energy be compensated for by a change in energy somewhere in the universe. Where? your arm muscles burn some chemical energy

© 2015 Pearson Education, Inc.

Checkpoint 7.16

7.16 Suppose that instead of choosing Earth and the ball as our system in the previous discussion, we had chosen to consider just the ball. Does it make sense to speak about the gravitational potential energy of the ball (the way we speak of its kinetic energy)?

No – ball is not a closed system. It doesn't fall by itself, an interaction requires two objects.

Though people say this, it is sloppy. Potential energy requires 2 interacting objects (at least)

© 2015 Pearson Education, Inc.

Section 7.9
Question 8

The gravitational potential energy of a particle at a height z above Earth's surface

1. depends on the height z.
2. depends on the path taken to bring the particle to z.
3. both 1 and 2

© 2015 Pearson Education, Inc.

Section 7.9
Question 8

The gravitational potential energy of a particle at a height z above Earth's surface

✔ 1. depends on the height z.
2. depends on the path taken to bring the particle to z.
3. both 1 and 2

© 2015 Pearson Education, Inc.

Problem

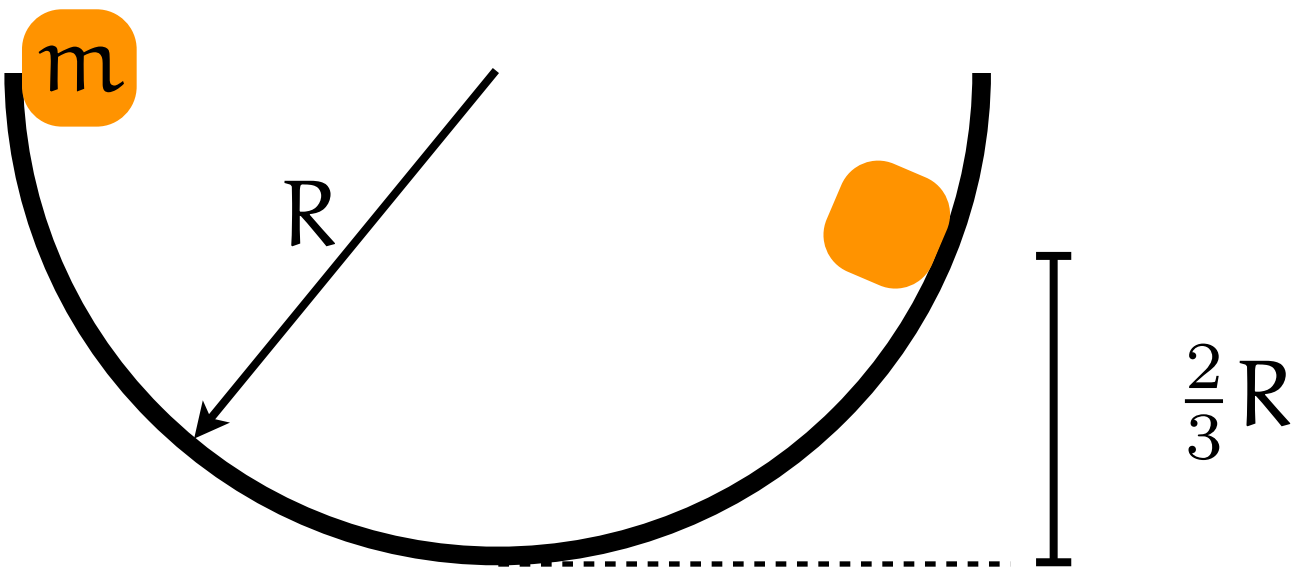

A ball slides in a frictionless bowl, released from rest at the top. When it reaches a height 2/3R from the top, what is its speed?

Problem

Change in KE = - change in U

let bottom of bowl be height 0

$K_f - K_i = \frac{1}{2}mv_f^2 - 0 = \frac{1}{2}mv_f^2$

$U_f - U_i = mg(2/3\ R) - mg(R) = -mgR/3$

$\frac{1}{2}mv_f^2 = mgR/3$

$v_f^2 = 2gR/3$

© 2015 Pearson Education, Inc.

Speed at the bottom of the ramp?

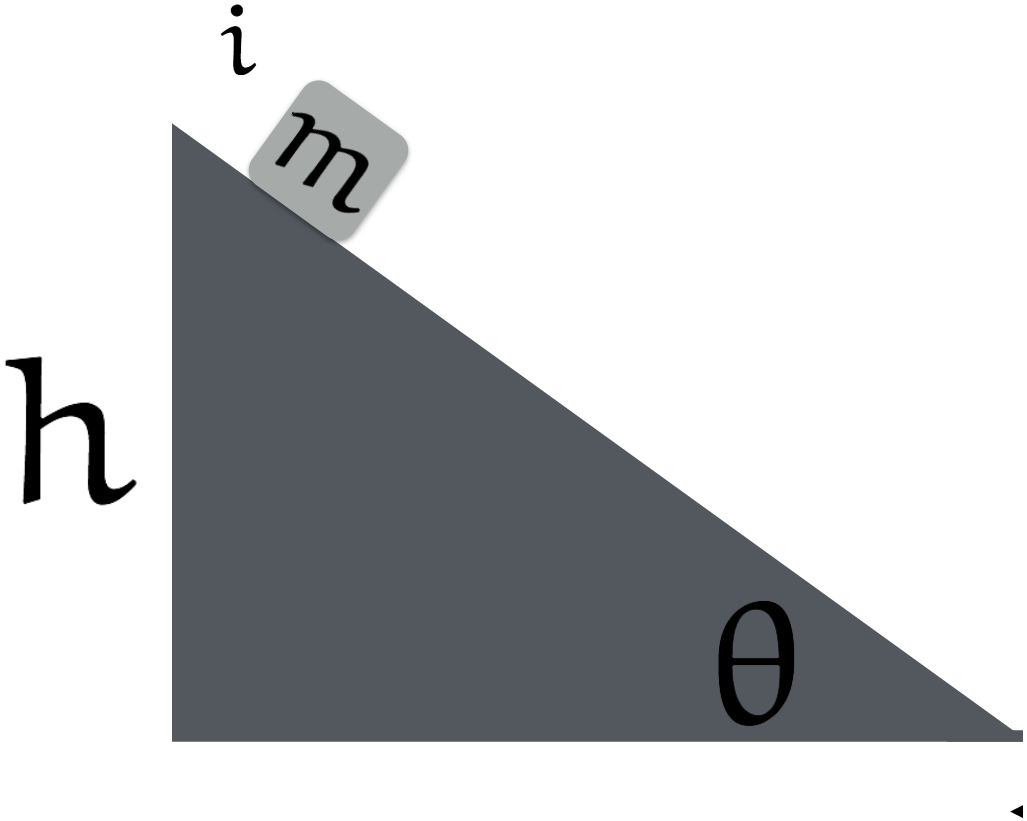

Frictionless, released from rest.

© 2015 Pearson Education, Inc.

Speed at the bottom of the ramp?

change K = - change in U

let floor be height 0 – *always need to define a zero point*

$K_f - K_i = \frac{1}{2}mv_f^2 - 0 = \frac{1}{2}mv_f^2$

$U_f - U_i = mgh - 0 = mgh$

$\frac{1}{2}mv_f^2 = mgh$

$v_f^2 = 2gh$

the same dropping a ball from height h

© 2015 Pearson Education, Inc.

Section 7.10: Dissipative interactions

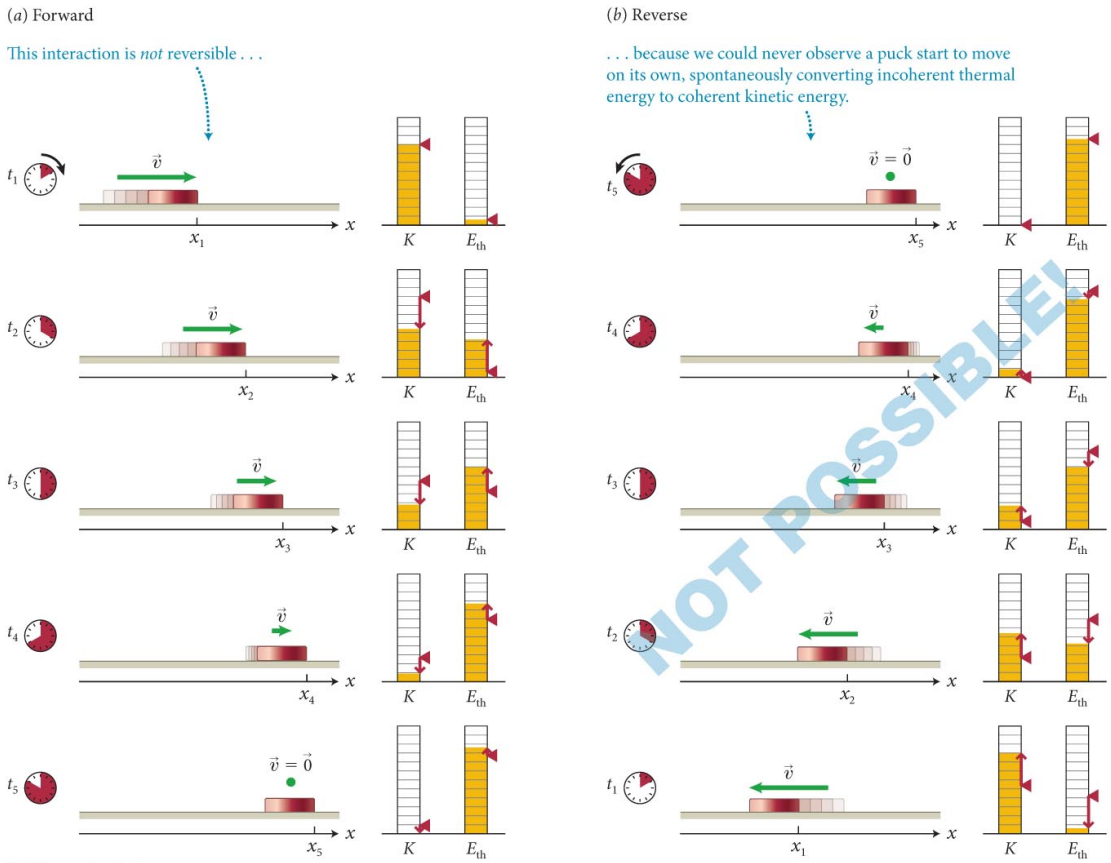

- An example of a dissipative interaction is shown below:
  - Dissipative interactions are irreversible.
  - There is a change in thermal energy in dissipative interactions.

© 2015 Pearson Education, Inc.

Section 7.10: Dissipative interactions

- In the example shown previously, the friction acting on the puck causes its kinetic energy to be converted to thermal energy.
- Since there is no change in potential energy and there is no source energy, energy conservation simplifies to

$$\Delta K + \Delta E_{\text{th}} = 0$$

which can be written as

$$\Delta K = -\Delta E_{\text{th.}}$$

- In this example only the kinetic energy of the puck changes, and therefore $\Delta K = \Delta K_{\text{puck}}$.
- This is an irreversible interaction because incoherent thermal energy cannot spontaneously convert to coherent kinetic energy.

© 2015 Pearson Education, Inc.

Section 7.10: Dissipative interactions

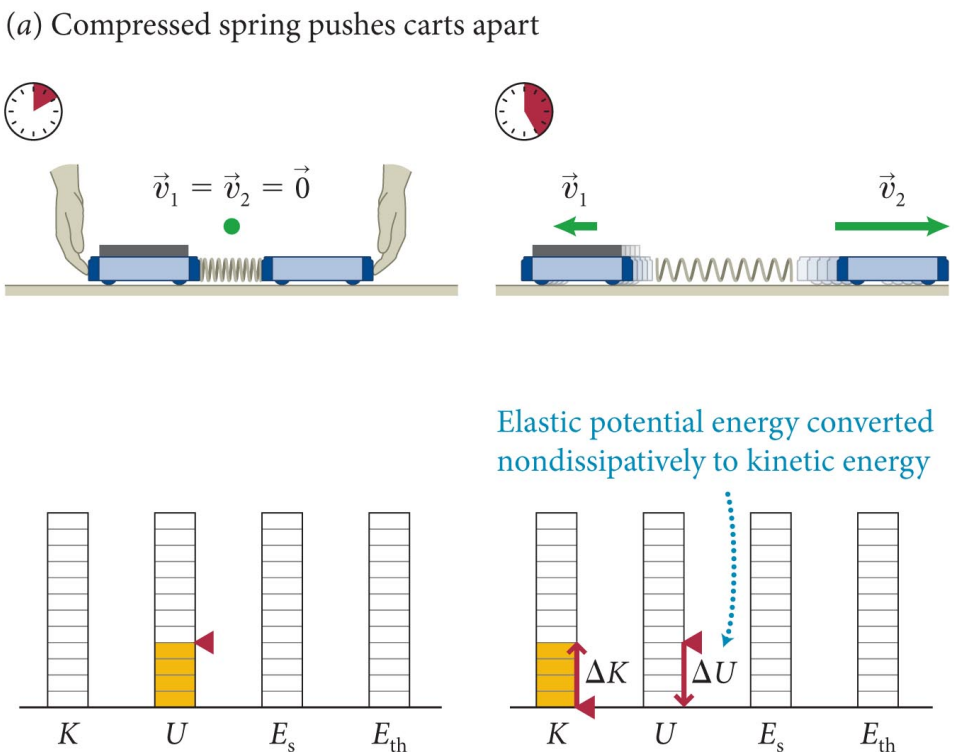

- The figure below shows an explosive separation.
- The interaction is reversible because one form of coherent energy (elastic potential energy) is converted to another form of coherent energy (kinetic energy).
- This type of nondissipative explosive separation is described by $\Delta K + \Delta U = 0$.

© 2015 Pearson Education, Inc.

Section 7.10: Dissipative interactions

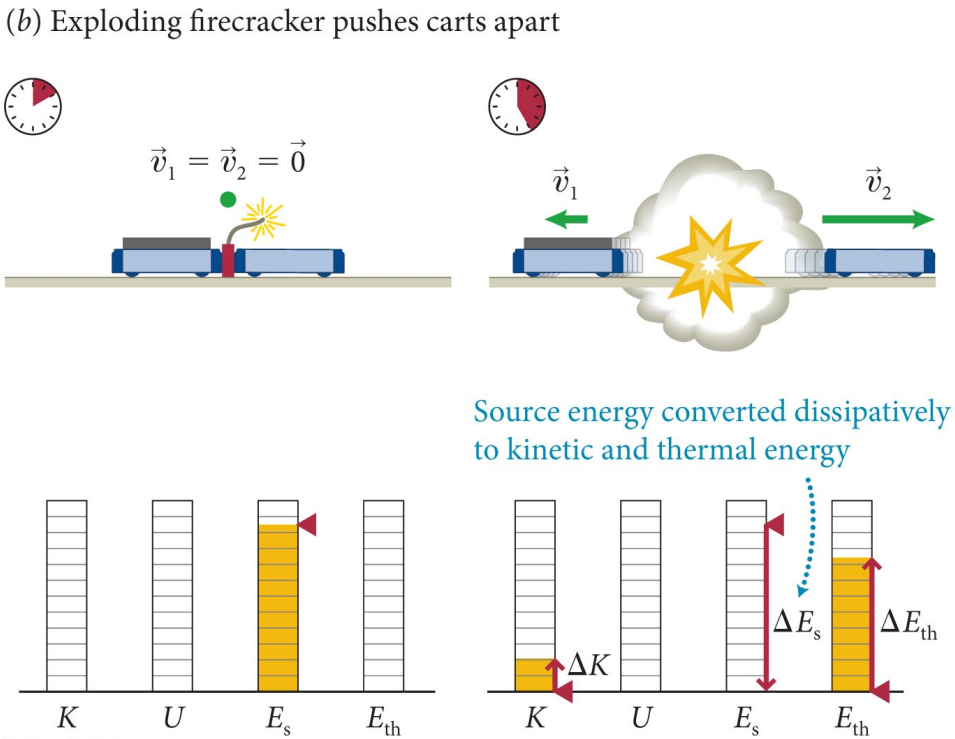

- The interaction shown is an irreversible explosive separation.
- During the separation, stored chemical energy in the firecracker is partly converted to (coherent) kinetic energy and partly to (incoherent) thermal energy.
- For this interaction, we get

$$\Delta K + \Delta E_{\text{chem}} + \Delta E_{\text{th}} = 0$$

© 2015 Pearson Education, Inc.

Section 7.10
Question 9

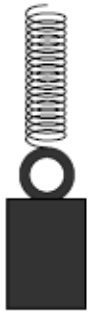

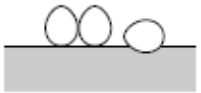

In the following figure, a 10-kg weight is suspended from the ceiling by a spring. The weight-spring system is at equilibrium with the bottom of the weight about 1 m above the floor. The spring is then stretched until the weight is just above the eggs. When the spring is released, the weight is pulled up by the contracting spring and then falls back down under the influence of gravity.

On the way down, it

1. reverses its direction of travel well above the eggs.
2. reverses its direction of travel precisely as it reaches the eggs.
3. makes a mess as it crashes into the eggs.

© 2015 Pearson Education, Inc.

Section 7.10
Clicker Question 9

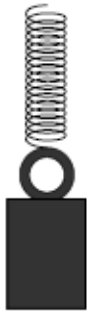

In the following figure, a 10-kg weight is suspended from the ceiling by a spring. The weight-spring system is at equilibrium with the bottom of the weight about 1 m above the floor. The spring is then stretched until the weight is just above the eggs. When the spring is released, the weight is pulled up by the contracting spring and then falls back down under the influence of gravity.

On the way down, it

1. reverses its direction of travel well above the eggs.
2. ✔ reverses its direction of travel precisely as it reaches the eggs.
3. makes a mess as it crashes into the eggs.

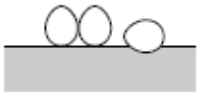

© 2015 Pearson Education, Inc.

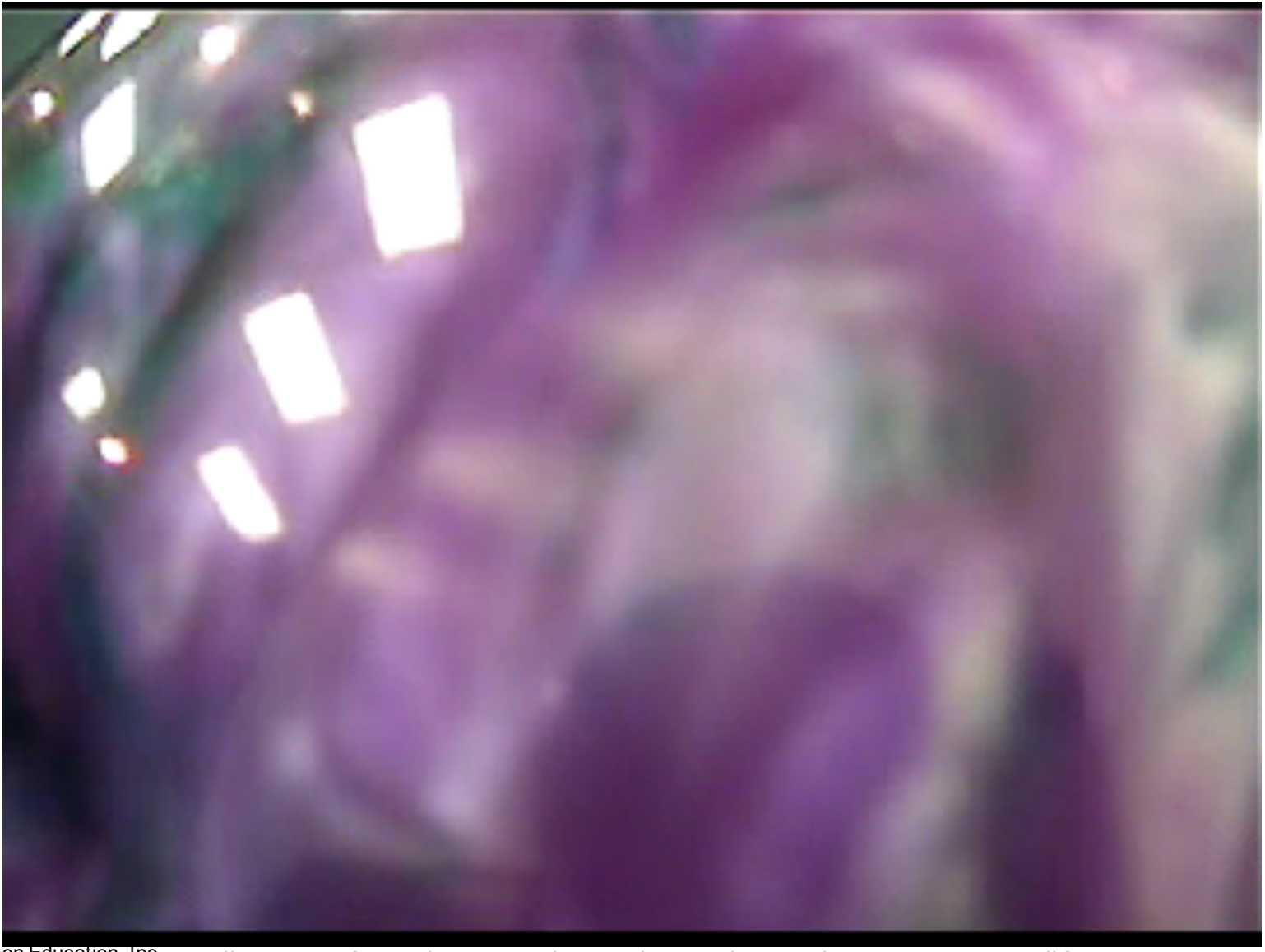

© 2015 Pearson Education, Inc.

http://physics.wfu.edu/demolabs/demos/avimov/bychptr/chptr3_energy.htm#ConservationEnergy

Example 7.5 Path independence of gravitational potential energy

Ball A is released from rest at a height h above the ground. Ball B is launched upward from the same height at initial speed $v_{B,\mathrm{i}}$. The two balls have the same inertia m. Consider this motion from the instant they are released to the instant they hit the ground.

© 2015 Pearson Education, Inc.

Example 7.5 Path independence of gravitational potential energy (cont.)

(a) Using kinematics, show that the change in kinetic energy is the same for both balls.

(b) Show that this change in kinetic energy is equal to the negative of the change in the gravitational potential energy of the Earth-ball system between positions $x = +h$ and $x = 0$.

© 2015 Pearson Education, Inc.

Example 7.5 Path independence of gravitational potential energy (cont.)

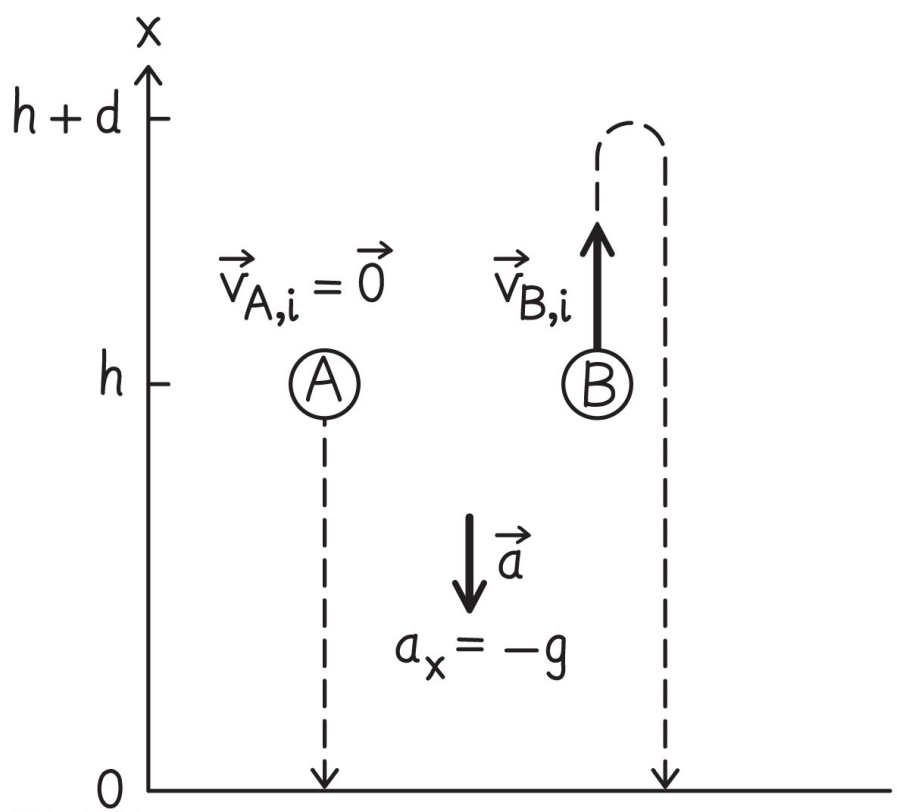

❶ GETTING STARTED I begin by representing these two motions graphically (Figure 7.29). Ball A drops straight down; ball B first rises a distance *d* above the launch position *h* and then falls from a height *h* + *d*.

© 2015 Pearson Education, Inc.

Example 7.5 Path independence of gravitational potential energy (cont.)

❷ DEVISE PLAN I can obtain the initial kinetic energies from the initial speeds, which are given. So all I need to do is calculate the final speeds using the kinematics equations for motion at constant acceleration from Chapter 3.

From my sketch, I see that the x component of the acceleration of the balls is given by $a_x = -g$. For part b I can use Eq. 7.20 to calculate the change in gravitational potential energy.

$$\Delta U^G = U_f^G - U_i^G = mg(x_f - x_i) = mgx_f - mgx_i$$

© 2015 Pearson Education, Inc.

Example 7.5 Path independence of gravitational potential energy (cont.)

❸ EXECUTE PLAN (*a*) The time interval ball A takes to fall to the ground can be obtained from Eq. 3.7:

$$\Delta x = x_{\mathrm{f}} - x_{\mathrm{i}} = 0 - h = \upsilon_{\mathrm{A}\,x,\mathrm{i}}\Delta t - \tfrac{1}{2}g(\Delta t)^2$$

$$= -\tfrac{1}{2}g(\Delta t)^2$$

$$(\Delta t)^2 = \frac{2h}{g}. \qquad (1)$$

© 2015 Pearson Education, Inc.

Example 7.5 Path independence of gravitational potential energy (cont.)

❸ EXECUTE PLAN The x component of the ball's final velocity is, from Eq. 7.14, $v_{A\,x,f} = v_{A\,x,i} - g\Delta t = -g\Delta t$, and now I can calculate the kinetic energy of ball A just before it strikes the ground:

$$K_{A,f} = \tfrac{1}{2}mv_{A,f}^2 = \tfrac{1}{2}m\left[-g\Delta t\right]^2 = \tfrac{1}{2}mg^2\left(\frac{2h}{g}\right) = mgh. \qquad (2)$$

Because the ball begins at rest, $K_{A,i} = 0$, and so the change in kinetic energy is $\Delta K_A = K_{A,f} - K_{A,i} = mgh$.

Could have used $v_f^2 = v_i^2 + 2a\Delta x$

© 2015 Pearson Education, Inc.

Example 7.5 Path independence of gravitational potential energy (cont.)

❸ EXECUTE PLAN Equation 2 holds for any value of h. After reaching its highest position, ball B falls a distance $h + d$ to the ground, and so, substituting $h + d$ for h in Eq. 2, I obtain the final kinetic energy of ball B: $K_{B,f} = mg(h + d)$.

To determine d, I examine ball B's motion from its initial position $x_i = h$ to the top of its path, where $x_f = h + d$, and again use Eq. 3.7:

$$\Delta x = (h + d) - h = d = \upsilon_{B\,x,i}\Delta t_{top} - \tfrac{1}{2}g(\Delta t_{top})^2, \tag{3}$$

but the time interval Δt_{top} required to reach the top of the trajectory is not known.

© 2015 Pearson Education, Inc.

Example 7.5 Path independence of gravitational potential energy (cont.)

❸ EXECUTE PLAN I do know, however, that the ball's velocity at the top is zero, and so I can say, again using Eq. 7.14, that $v_{\mathrm{B}\,x,\mathrm{top}} = 0 = v_{\mathrm{B}\,x,\mathrm{i}} - g\Delta t_{\mathrm{top}}$, or $\Delta t_{\mathrm{top}} = v_{\mathrm{B}\,x,\mathrm{i}}/g$. Equation 3 then becomes

$$d = v_{\mathrm{B}x,\mathrm{i}}\left(\frac{v_{\mathrm{B}x,\mathrm{i}}}{g}\right) - \tfrac{1}{2}g\left(\frac{v_{\mathrm{B}x,\mathrm{i}}}{g}\right)^2 = \frac{v_{\mathrm{B,i}}^2}{g} - \tfrac{1}{2}\frac{v_{\mathrm{B,i}}^2}{g} = \tfrac{1}{2}\frac{v_{\mathrm{B,i}}^2}{g}.$$

© 2015 Pearson Education, Inc.

Example 7.5 Path independence of gravitational potential energy (cont.)

❸ EXECUTE PLAN The final kinetic energy of ball B is thus

$$K_{\mathrm{B,f}} = mg(h+d) = mgh + mg\left(\frac{1}{2}\frac{\upsilon^2_{\mathrm{B,i}}}{g}\right)^2 = mgh + \frac{1}{2}m\upsilon^2_{\mathrm{B,i}}.$$

Because $K_{\mathrm{B,i}} = \frac{1}{2}m\upsilon^2_{\mathrm{B,i}}$ is the initial kinetic energy of ball B, the gain in kinetic energy for ball B is $\Delta K_{\mathrm{B}} = K_{\mathrm{B,f}} - K_{\mathrm{B,i}} = mgh$, which is indeed equal to that of ball A (Eq. 2). ✔

© 2015 Pearson Education, Inc.

Example 7.5 Path independence of gravitational potential energy (cont.)

❸ EXECUTE PLAN (*b*) According to Eq. 7.20, the change in gravitational potential energy is

$$\Delta U^G = mg(x_f - x_i) = mg(0 - h) - mgh. \checkmark$$

This result is equal in magnitude to the gains in the balls' kinetic energies I found in part *a*.

© 2015 Pearson Education, Inc.

Example 7.5 Path independence of gravitational potential energy (cont.)

❹ EVALUATE RESULT Because I obtained the same result in two ways, I can be quite confident of my answer. My result further confirms that the change in potential energy is independent of the path taken and depends on only the endpoints of the path.

© 2015 Pearson Education, Inc.

Chapter 7: Summary

Concepts: The basics of interactions

- An **interaction** is an event that produces either a physical change or a change in motion. A *repulsive interaction* causes the interacting objects to accelerate away from each other, and an *attractive interaction* causes them to accelerate toward each other.
- The **interaction range** is the distance over which an interaction is appreciable. A long-range interaction has an infinite range; a short-range interaction has a finite range.

© 2015 Pearson Education, Inc.

Chapter 7: Summary

Concepts: The basics of interactions

- A **field** is a model used to visualize interactions between objects. According to this model, each object that takes part in an interaction produces a field in the space surrounding itself, and the fields mediate the interaction between the objects.

© 2015 Pearson Education, Inc.

Chapter 7: Summary

Concepts: The basics of interactions

- A **fundamental interaction** is one that cannot be explained in terms of other interactions. The four known fundamental interactions are
  - the **gravitational interaction** (a long-range attractive interaction between objects that have *mass*),
  - the **electromagnetic interaction** (a long-range interaction between objects that have *electrical charge*; this interaction can be either attractive or repulsive),
  - the **weak interaction** (a short-range repulsive interaction between subatomic particles), and
  - the **strong interaction** (a short-range interaction between *quarks*, the building blocks of protons, neutrons, and certain other subatomic particles; this interaction can be either attractive or repulsive).

© 2015 Pearson Education, Inc.

Chapter 7: Summary

Quantitative Tools: The basics of interactions

- If two objects of inertias m_1 and m_2 interact, the ratio of the x components of their accelerations is

$$\frac{a_{1x}}{a_{2x}} = -\frac{m_2}{m_1}.$$

© 2015 Pearson Education, Inc.

Chapter 7: Summary

Concepts: Potential energy

- **Potential energy** is a coherent form of internal energy associated with reversible changes in the *configuration* of an object or system. Potential energy can be converted entirely to kinetic energy.
- **Gravitational potential energy** is the potential energy associated with the relative position of objects that are interacting gravitationally.

© 2015 Pearson Education, Inc.

Chapter 7: Summary

Concepts: Potential energy

- **Elastic potential energy** is the potential energy associated with the reversible deformation of objects.
- Changes in potential energy are *independent of path*. This means that the change in an object's potential energy as the object moves from a position x_1 to any other position x_2 depends *only* on x_1 and x_2, and *not* on the path the object takes in moving from x_1 to x_2.

© 2015 Pearson Education, Inc.

Chapter 7: Summary

Quantitative Tools: Potential energy

- The potential energy U of a system of two interacting objects can always be written in the form

$$U = U(x),$$

where $U(x)$ is a unique function of a position variable x that quantifies the configuration of the system.

- Near Earth's surface, if the vertical coordinate of an object of inertia m changes by Δx, the gravitational potential energy U^G of the Earth-object system changes by

$$\Delta U^G = mg\Delta x.$$

© 2015 Pearson Education, Inc.

Chapter 7: Summary

Concepts: Energy dissipation during interactions

- All energy can be divided into two fundamental classes:
  - Energy associated with motion (kinetic energy) and
  - Energy associated with the configuration of interacting objects (potential energy).
- Each class of energy comes in two forms: *coherent* and *incoherent*:
  - Energy is coherent if it involves ordered motion or configuration; it is incoherent if it involves random motion or configuration. For example, the kinetic energy of a moving object is coherent because all of its atoms move in the same way, whereas the thermal energy of an object is incoherent because the atoms move randomly.

© 2015 Pearson Education, Inc.

Chapter 7: Summary

Concepts: Energy dissipation during interactions

- **Source energy** E_s is incoherent energy (such as chemical, nuclear, solar, and stored solar energy) used to produce other forms of energy.
- **Dissipative interactions** are irreversible interactions that involve changes in thermal energy.
- **Nondissipative interactions** are reversible interactions that convert kinetic energy to potential energy, and vice versa.

© 2015 Pearson Education, Inc.

Chapter 7: Summary

Quantitative Tools: Energy dissipation during interactions

$$E_{mech} = K + U.$$

- During a dissipative interaction, the sum of the changes in all forms of energy in a closed system is zero:

$$\Delta K + \Delta U + \Delta E_s + \Delta E_{th} = 0.$$

- During a nondissipative interaction, the mechanical energy of a closed system does not change:

$$\Delta E_{mech} = \Delta K + \Delta U = 0.$$

© 2015 Pearson Education, Inc.